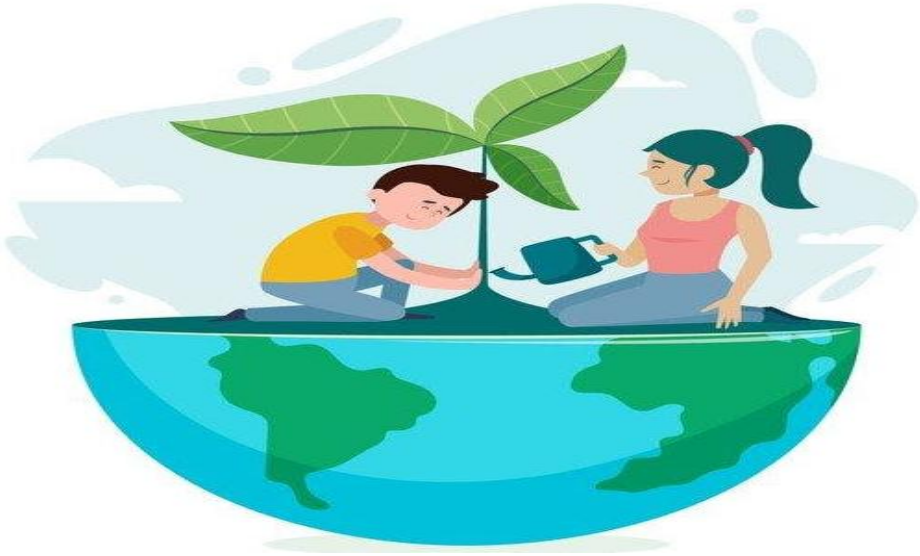

DELHI PUBLIC SCHOOL, GANDHINAGAR

SESSION : 2024-25

CLASS -II

SUBJECT- EVS

MY BUDDY

Term:- I

- **Class Assignments**
- **Subject Enrichment Activities**
- **Revision Worksheets**
- **Mock Test Paper**

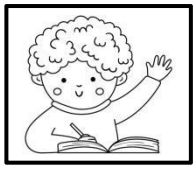

DELHI PUBLIC SCHOOL, GANDHINAGAR

Academic Session: 2024-25

WORKSHEET – 1

Name :_____ **Date : _____**

Topic: Chapter-1 (About Me)

I. Fill in the blanks to complete your details:-

ABOUT ME

My name is_____.

I like to play _____ .

My favourite food is _____

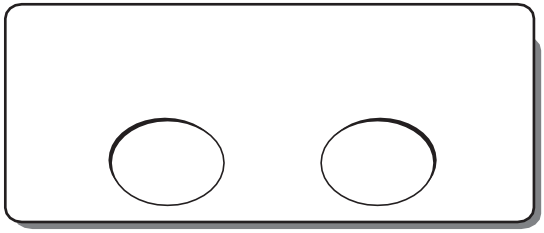

Colour the circles with the colour of your eyes.

How do you identify yourself?

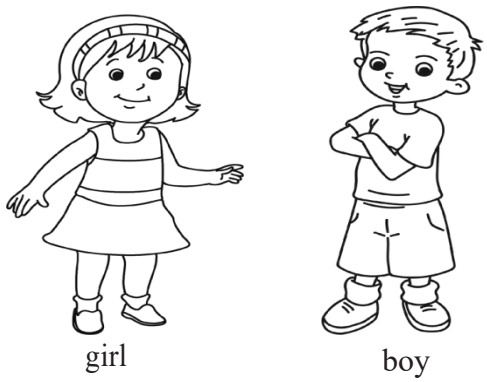

Colour the picture.

I am_____ years old.

My favourite colour is _____

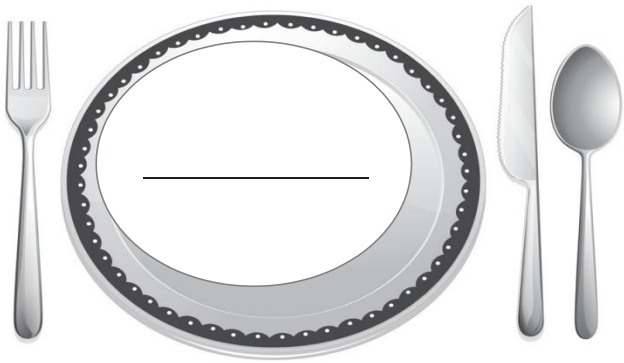

Remarks:_____ **Teacher's Sign:_____**

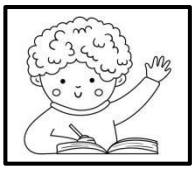

DELHI PUBLIC SCHOOL, GANDHINAGAR

Academic Session: 2024-25

WORKSHEET – 2

Name :_____ **Date : _____**

Topic: Chapter- 2 (Human Body)

I. Fill in the blanks with the correct words:

1. Our_____(legs/hands) help us to write.
2. Our_____(nose/legs) help us to walk.
3. _____(Nose/Tongue) helps us to taste.
4. There are_____(two/five) sense organs.

II.

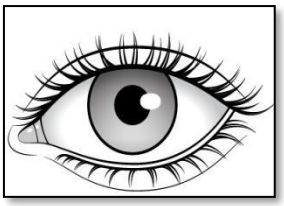

Observe the picture and answer the questions:

1. a) Which part of the body is shown in the given picture?

Ans. _____

b) Write its function.

Ans._____

_____

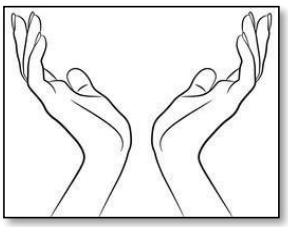

2. a) Which part of the body is shown in the given picture?

Ans._____

b) Write its function.

Ans._____

_____

III a) Rearrange the jumbled words.

a) RBAIN _____

b) REHAT _____

c) GNLUS _____

d) AOSTMHC _____

b) Circle the organs present inside our body.

Nose	Hair	Stomach
Ears	Brain	Heart
Lungs	Eyes	Nose

IV. Write True or False.

1. The body parts which we cannot see are called external organs. _____

2 . Heart is an external organ. _____

3. We can push, pull and throw things using our arms only. _____

4. Leg is an external organ. _____

5. We do not grow into an adult. _____

V. Draw, name and colour any two sense organ.

Remarks:_____ **Teacher's Sign:_____**

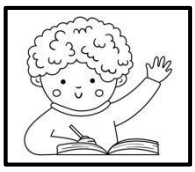

DELHI PUBLIC SCHOOL, GANDHINAGAR

Academic Session: 2024-25

WORKSHEET – 3

Name :_____ **Date : _____**

Topic: Chapter -3 (My Wonderful Family)

Q-I. Fill in the blanks (CBE Based)

1. My mother's daughter is my_____.
2. My mother is my father's_____.
3. My father has one sister. She is my _____.
4. My grandfather's wife is my_____.
5. My uncle and aunt's children are my_____.
6. I live in a_____family.

Q-II. Tick the correct answer.

1. Ranjan lives in a family consisting of nine members. It is a _____ family.

   (a) small (b) medium (c) big

2. All members of a family have a common _____.

   (a) Surname (b) first name (c) none of these

3. The brother of someone's father is her/his _____.

   (a) uncle (b) nephew (c) none of the these

4. Nisha lives with her parents. There are only three members in her family.

   It is a _____ family.

   (a) big (b) small (c) joint

Remarks:_____ **Teacher's Sign:_____**

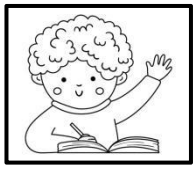

DELHI PUBLIC SCHOOL, GANDHINAGAR

Academic Session: 2024-25

WORKSHEET – 4

Name :_____ **Date : _____**

Topic: Chapter-4 (We Need Food)

I. Fill the given table:

1	Two milk products		
2	Two fruits		
3	Two vegetables		
4	Two food from plants		
5	Two food from animals		
6	Two meals		

II. Tick the correct answer.

1. We eat breakfast in the _____.

   (a) morning (b) evening (c) night

2. We usually eat _____ main meals in a day.

   (a) two (b) three (c) five

3. Fruits are eaten _____.

   (a) after cooking (b) raw (c) without washing

4. The food items that protects us from falling ill are called _____ foods.

   (a) protective (b) bodybuilding (c) energy-giving

Remarks:_____ **Teacher's Sign:_____**

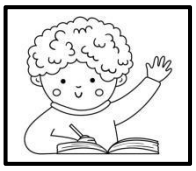

DELHI PUBLIC SCHOOL, GANDHINAGAR

Academic Session: 2024-25

WORKSHEET – 5

Name :_____ **Date : _____**

Topic: Chapter-5 (Clothes We Wear)

I. Fill in the blanks with the given words:

warm, protect, cotton, raincoat, gumboots, silk, uniform

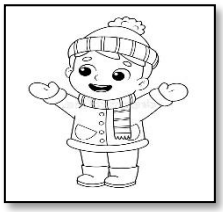

1. Clothes_____us from heat, cold and rain.
2. We wear_____clothes in summer.
3. Woollen clothes keep us_____.
4. We use_____and_____when it rains.
5. Children wear _____ when they go to school.
6. We get _____ from a silkworm.

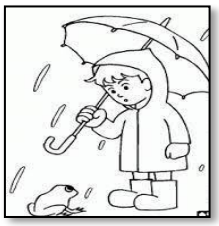

II. Look at the pictures given below and answer the questions that follow.

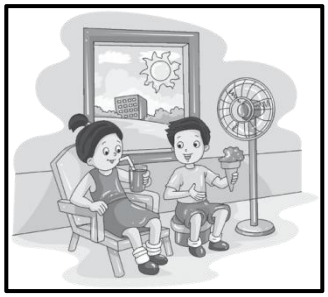

1. Name the season. _____
2. What type of clothes are worn during this season?

_____

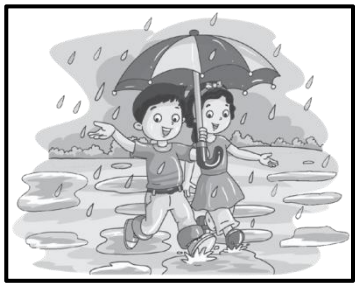

1. Identify the season. _____
2.

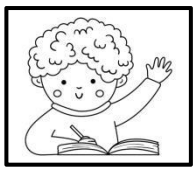

Name the thing shown in the picture that is used to protect ourselves from rain.

_____

Remarks:_____ **Teacher's Sign:_____**

DELHI PUBLIC SCHOOL, GANDHINAGAR

Academic Session: 2024-25

WORKSHEET – 6

Name :_____ **Date : _____**

Topic: Chapter - 6 (We Need Shelter)

I. Identify the given pictures of different types of houses and fill the missing letters:

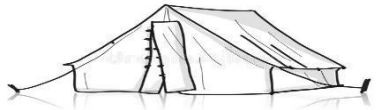

T_____N_____

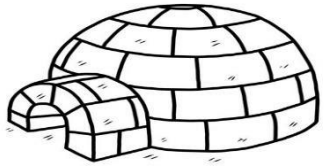

IG____O____

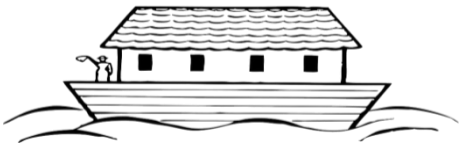

H_____U____EBO____T

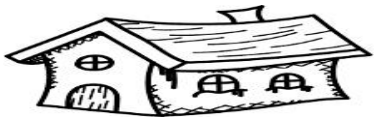

___U___

II. Give one word for each of the following.

1. A house on wheels _____
2. A house that floats on water _____
3. A house made of cloth _____
4. A house made of snow _____
5. A big house with lawn. _____
6. A multi-storeyed building. _____

Remarks:_____ **Teacher's Sign:_____**

DELHI PUBLIC SCHOOL, GANDHINAGAR

Academic Session: 2024-25

WORKSHEET – 7

Name :_____ **Date :** _____

Topic: Chapter - 7 (Be Safe and Healthy)

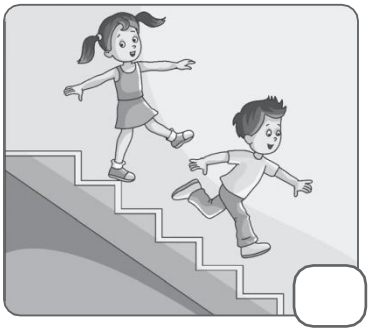

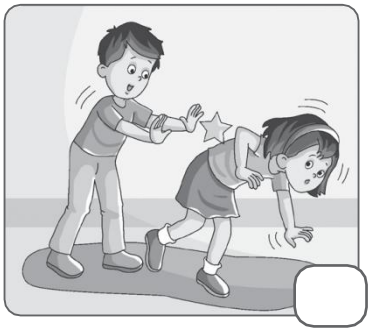

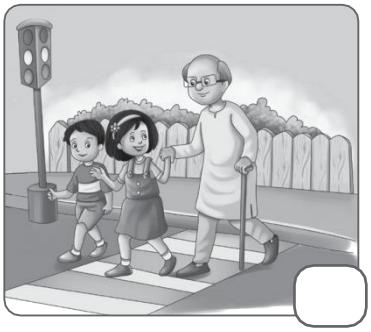

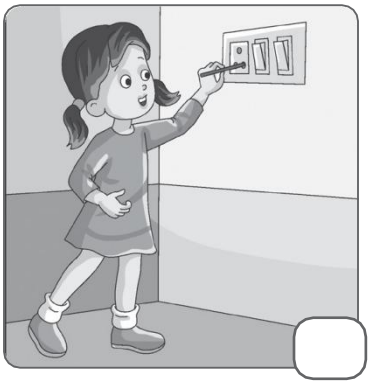

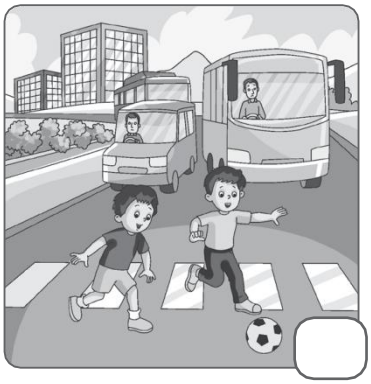

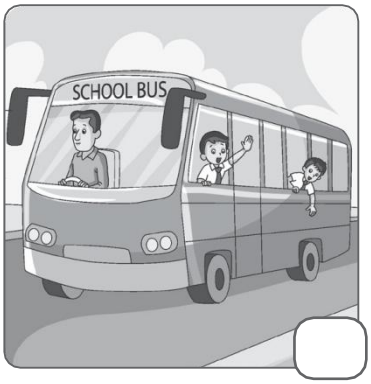

A. Look at the pictures given below. Tick the pictures in which safety rules have been followed.

1. Is it a good habit to push others? ☐ Yes ☐ No
2. Is it safe to play on the road? ☐ Yes ☐ No

B. Tick the correct answer.

1. While riding a bicycle, we should always keep to_____.

(a) the left of the road (b) the middle of the road

(c) the right of the road (d) the front of a vehicle

2. We should always wear a helmet while riding a_____.

(a) bicycle (b) bus

(c) camel (d) car

safety

H	G	A	Q	U	E	U	E	J	P	V	F
K	F	O	O	T	P	A	T	H	C	V	I
Y	A	C	C	I	D	E	N	T	S	P	R
T	H	A	N	K	Y	O	U	U	V	E	S
P	J	C	Y	N	I	C	L	E	A	N	T
P	T	S	A	F	E	T	Y	F	D	C	A
D	E	I	E	D	P	L	E	A	S	E	I
C	O	F	U	S	I	G	N	A	L	S	D

Find the following words in the puzzle.
Words are hidden → and ↓ .

ACCIDENTS
CLEAN
FIRSTAID
FOOTPATH
PLEASE
QUEUE
SAFETY
SIGNALS
THANKYOU

Remarks:_____ **Teacher's Sign:**_____

DELHI PUBLIC SCHOOL, GANDHINAGAR

Academic Session: 2024-25

WORKSHEET – 8 SEA (10 marks)

Name :_____ **Date : _____**

I.

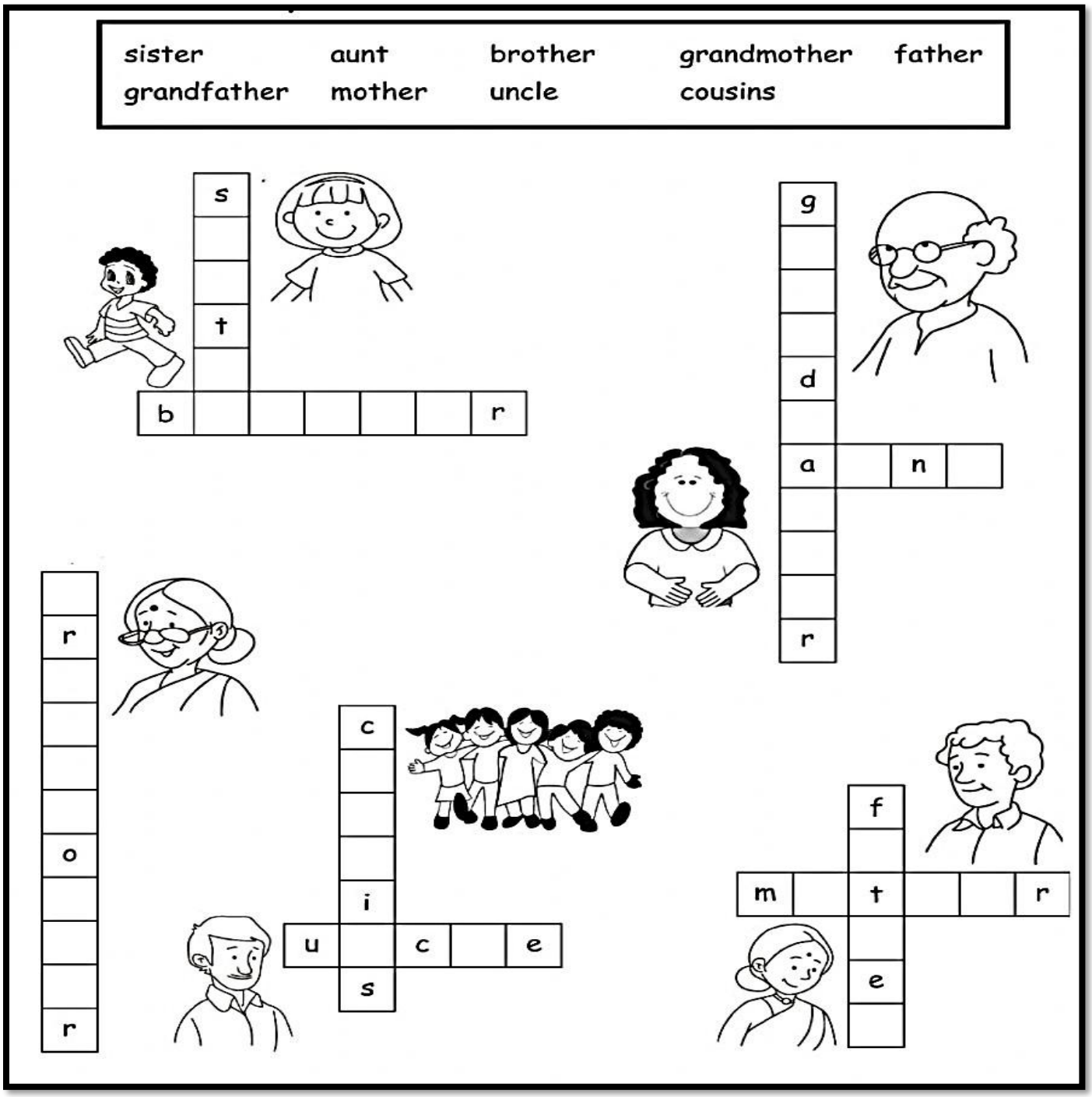

Complete the crossword puzzle: **(5 marks)**

II.

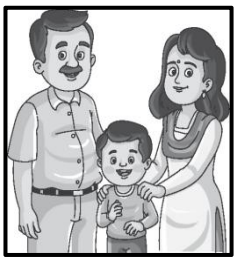

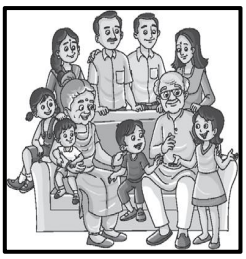

Identify and write the types of families shown in pictures.

(Joint family, Small family)

_____ _____

III.

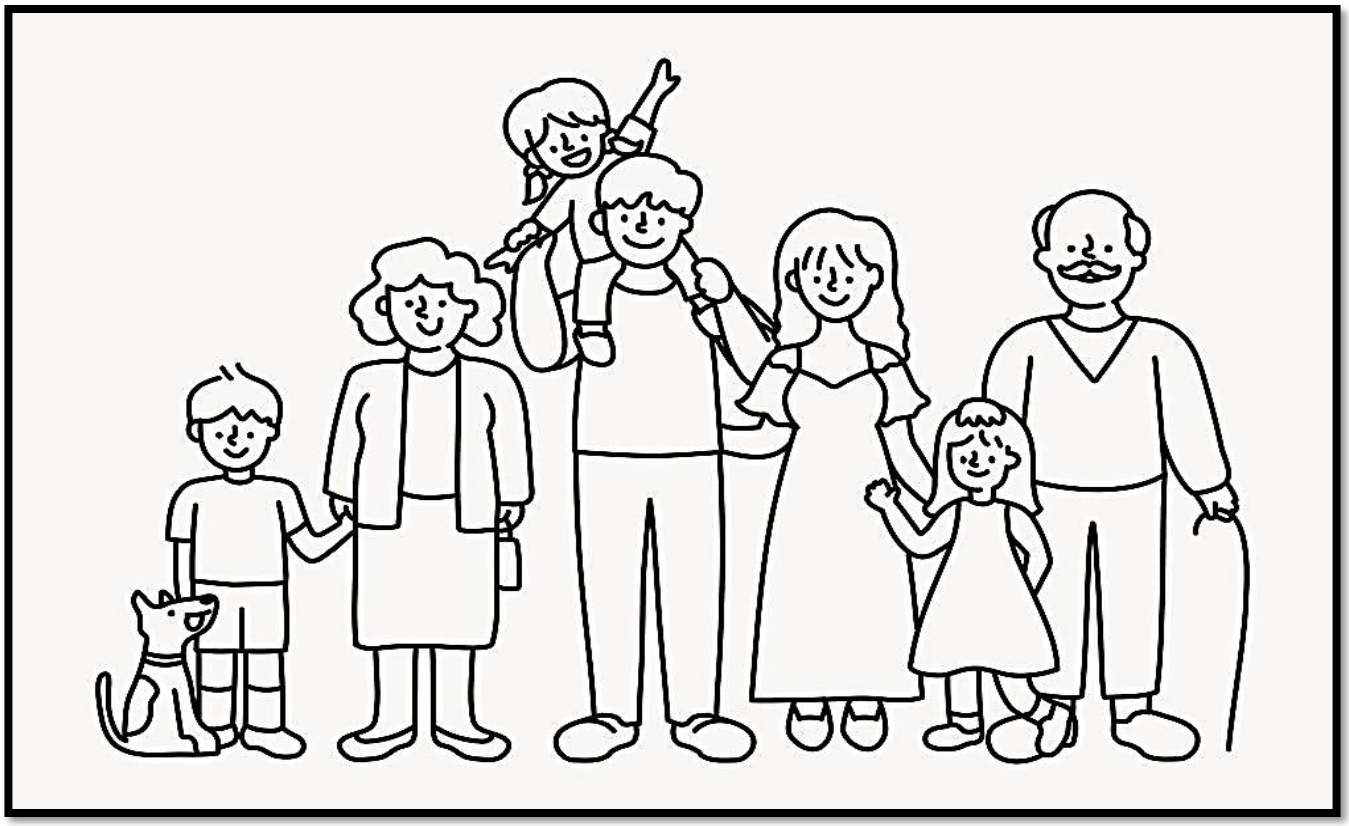

Colour the given picture:

Remarks:_____ **Teacher's Sign:_____**

DELHI PUBLIC SCHOOL, GANDHINAGAR

Academic Session: 2024-25

WORKSHEET – 9

Name :_____ **Date : _____**

I. Write (T) for the true statement and (F) for the false statement in the given box:

1. We should play with fire 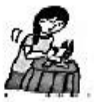 ☐
2. We should not play with electric switches 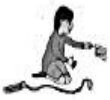 ☐
3. We should play in the stairs 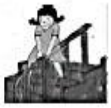 ☐
4. Always walk on the footpath. 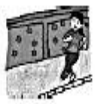 ☐
5. Always use Zebra Crossing 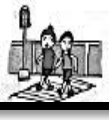 ☐

II.

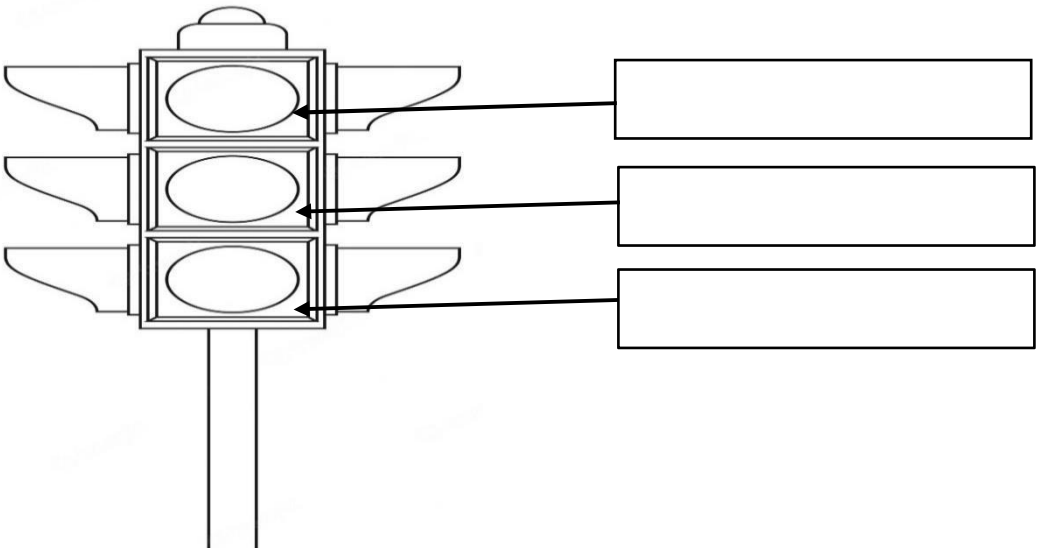

Colour the traffic light and write what the different traffic light indicates:

Remarks:_____ **Teacher's Sign:_____**

Delhi Public School -Gandhinagar (2024-25)

Class: II	EVS Model Paper for P.T-1	Date:
Time: 1 hour		M. Marks: 20

Name:_____Sec:_____Roll No.: _____

I. Choose the correct option. (CBE BASED) **(10 marks)**

1. My mother's brother is my _____.
   a) mother b) cousin c) uncle

2. The_____pumps the blood in our body.
   a) brain b) heart c) lungs

3.

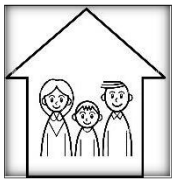

Riya, her mother and her father are going to the village where her uncle, aunt, grandfather and grandmother lives. Name the type of Sonal's family.

   a) No family b) Joint family c) Nuclear family

4. We have our own likes and dislikes as we all are_____and special.
   a) boys b) girls c) unique

5. What kind of work Ria can do to help her family?
   a) watering the plants b) fighting c) shouting

6.

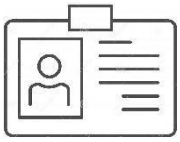

Identify the given picture of a card.
   a) birthday card b) identity card c) thankyou card

7. I run fast with the help of my _____.
   a) uncle b) eyes c) legs

8. My father's daughter is my _____.
   a) aunt b) son c) sister

9.

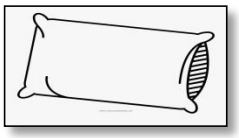

Ria loves to sleep on her soft pillow. She will use _____to differentiate between soft and hard.

   a) skin b) tongue c) teeth

10.

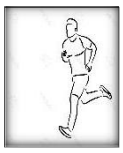

Ravi is a good runner. He is going to participate in the running competition. So, he should do lot of exercise to strengthen his _____.

a) legs b) stomach c) neck

II. Fill in the blanks. **(1½marks)**

wonderful, angry, Stomach

1. _____helps to digest the food we eat.
2. I get_____when someone breaks my toys.
3. Everyone loves a_____family.

III. Write True or False: **(1½marks)**

1. We should respect our elders. _____
2. Exercise makes us lazy and inactive. _____
3. Skin is the largest sense organ of our body. _____

IV. Give two examples for the following. **(2 marks)**

1. Any two external organs.

Ans. _____ _____

2. Any two relatives.

Ans. _____ _____

V. Who am I? **(1 mark)**

1. I help you to taste.

Ans. _____

2. I am your father's father.

Ans. _____

VI. Answer the following questions. **(2 marks)**

1. What is a joint family?

Ans. _____

_____

2. What is the function of taste buds?

Ans. _____

_____

VII. Draw, label and colour the following: **(2 marks)**

1. An external organ.

_____

2. An insect having family.

_____

Remarks:_____ **Teacher's Sign:**_____

Delhi Public School -Gandhinagar (2024-25)

Class: II	**EVS Model Paper for Half Yearly**	**Date:**
Time: 2 hour		**M. Marks: 40**

Name:_____Sec:_____Roll No.: _____

I. Choose the correct option. (CBE BASED) (20 marks)

1.

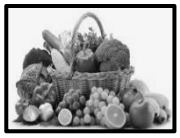

I want to be free from illness. So I should eat_____food.

a) junk b) protective c) stale

2. Kamal is a weaver. He weaves the yarn on a_____.

a) thread b) yarn c) loom

3. We play outdoor games in a_____.

a) hospital b) bank c) playground

4. Safety rules on the road has three main lights which we follow. What are those lights called?

a) traffic signal b) zebra crossing c) sign boards

5. Which unhealthy habit should we avoid?

a) sleeping on time b) watching too much TV c) eating healthy food

6.

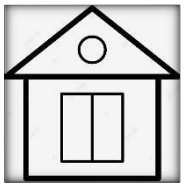

Saina lives on the 13th floor. What type of house she lives in?

a) Multi-storeyed building b) double storey house c) bungalow

7. Choose the correct order of making the yarn.

a) Plant – Fibre - Yarn-Spinning b) Fibre – Plant – Spinning - Yarn

c) Plant - Fibre- Spinning - Yarn

8. Houses made up of mud, straw, bamboo and wood are known as_____.

a) pucca house b) kutcha house c) igloo

9. What kind of clothes do we wear in the summer season?
a) woollen clothes b) plastic clothes c) light, cotton clothes

10. Lila came from school in the afternoon and ate a meal called_____.
a) dinner b) lunch c) breakfast

11. Reema is a doctor. She will wear her_____while going to the hospital.
a) swimming costume b) mechanic dress c) uniform

12. Raman eats plant products and milk products only, as he is a_____.
a) vegetarian b) non-vegetarian c) vegan

13. Varsha has a dance performance today. She is looking very pretty in her dancing _____.
a) uniform b) costume c) suit

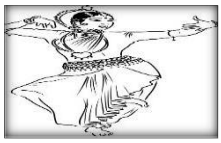

14. I always follow healthy food habit which includes-
a) eating healthy food b) drinking cold drinks c) avoid drinking water

15. An _____ draws a sketch of the house.
a) mason b) electrician c) architect

16. House boats can move easily as they are_____houses.
a) kutcha b) pucca c) portable

17. There is a leakage in the water pipes at Mona's house. She should call a _____ to fix it.
a) plumber b) policeman c) postman

18. Ady got hurt while playing in the garden. His aunt gave_____to him.
a) first aid b) work c) food

19. For correct posture, always keep your_____straight when you sit or stand.
a) back b) arm c) knees

20.

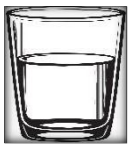

Our body needs a lot of water. So, we should drink at least_____glasses of water every day.

a) 20-30 b) 2-3 c) 6-8

II. Fill in the blanks: (5 marks)

1. We should sleep_____hours every night.
2. _____is a person who fits the electrical wires, lights, fans and bulbs.
3. Children wear_____to school.
4. Campers and soldiers live in a_____.
5. Cotton clothes allow_____to pass through.

III. Write True or False for the following sentences. (3 marks)

1. Most people in cities live in portable houses _____
2. It is healthy to eat food from roadside shops. _____
3. We should be rude to our family. _____

IV. Who am I? (3 marks)

1. I protect you from the diseases and help you to remain healthy.

Ans. _____

2. I am a house built in extremely cold places.

Ans. _____

3. You wear me in summer to keep your body cool.

Ans. _____

V. Give two examples. **(3 marks)**

1. Any two permanent houses.

Ans. _____ _____

2. Any two things we use in the rainy season.

Ans. _____ _____

3. Any two vegetables.

Ans. _____ _____

VI. Answer the following questions. **(4 marks)**

1. What are pukka houses?

Ans._____

_____

2. What are costumes?

Ans._____

_____

3. Why do we need food?

Ans._____

_____

4. Why should we exercise daily?

Ans._____

_____

VII. Draw, label and colour the following: **(2 marks)**

1. An energy giving food

2.

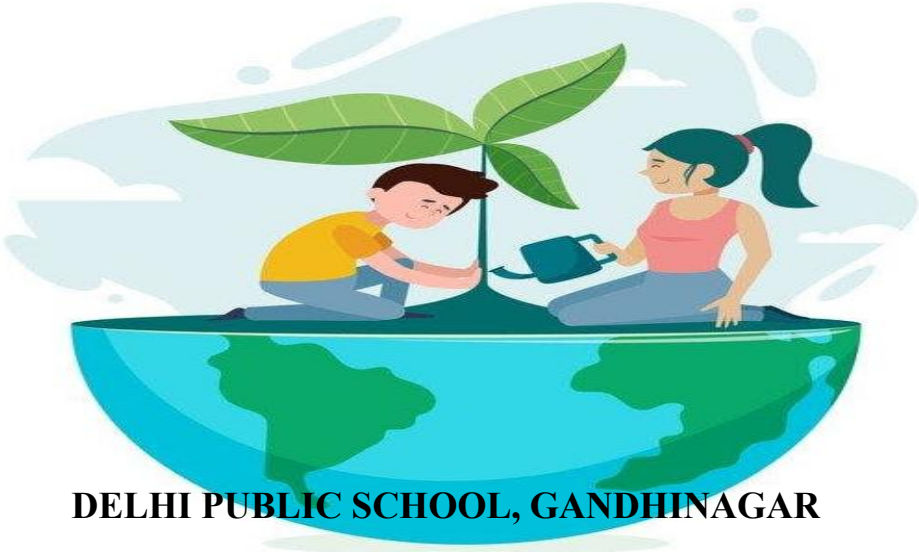

Any one woollen cloth

DELHI PUBLIC SCHOOL, GANDHINAGAR

SESSION : 2024-25

Class - II

SUBJECT- EVS

MY BUDDY

Term:- II

- **Class Assignments**
- **Subject Enrichment Activities**
- **Revision Worksheets**
- **Mock Test Paper**

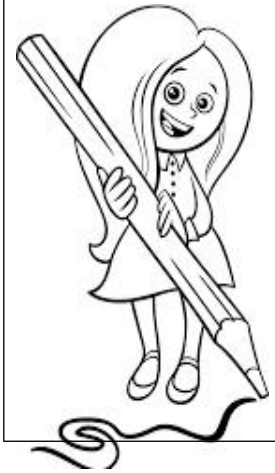

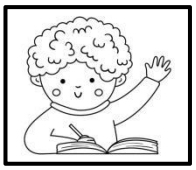

DELHI PUBLIC SCHOOL, GANDHINAGAR

Academic Session: 2024-25

WORKSHEET – 1

Name :_____ **Date : _____**

Topic: Chapter – 9 (Neighbours and Neighbourhood)

A. Give answer in one word.

1. Where do you go if you are injured? _____
2. Where do you go if someone steals your bicycle? _____
3. Where do you go to study? _____
4. Where do you go to play? _____
5. Where do you keep your money and jewellery? _____

B. Fill in the blanks.

1. The _____ treats the sick people and _____ looks after them.
2. A _____ is a place where children go to walk and play.
3. Children go to _____ to learn, read, write and play.
4. We buy fruits and vegetables from a _____.
5. We buy milk, curd and paneer from a _____.

C. Tick (✓) the correct answer.

1. An _____ brings sick and injured people to the hospital.

   (a) ambulance (b) train (c) bus

2. The _____ guards our neighbourhood.

   (a) doctor (b) postman (c) police

3. We buy things like wheat, rice and bread from a _____.

   (a) milk booth (b) grocery shop (c) greengrocer's shop

4. A _____ takes letters to different places.

   (a) postman (b) doctor (c) firefighter

5. Which of the following things is kept in a bank?

   (a) postcards (b) medicines (c) jewellery

D. Identify the following places that are found in a neighbourhood and match the columns.

Column A	Column B
1. 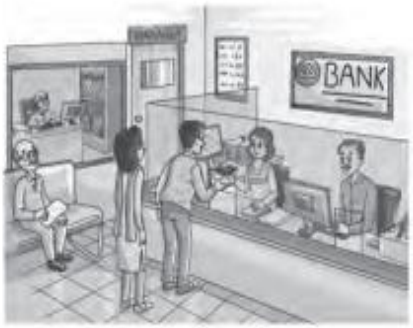	(a) a place with a lot of open space
2. 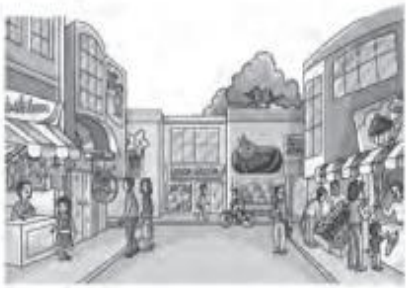	(b) a place where we go when we are in trouble
3. 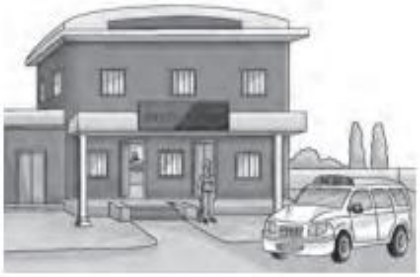	(c) a place where we keep our money
4. 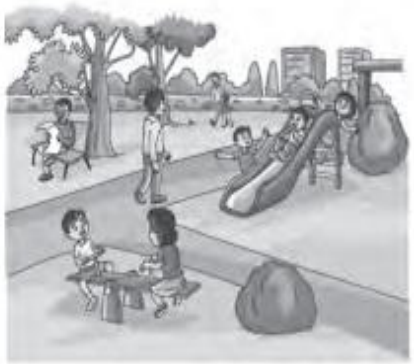	(d) a place we buy fruits, vegetables, dairy items and other things

Remarks:_____ **Teacher's Sign:_____**

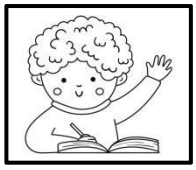

DELHI PUBLIC SCHOOL, GANDHINAGAR

Academic Session: 2024-25

WORKSHEET – 2

Name :_____ **Date : _____**

Topic: Chapter - 10 (People We Need)

COMMUNITY HELPERS

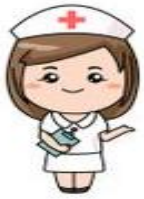

Identify and fill color in front of the correct answer

NURSE

WAITER

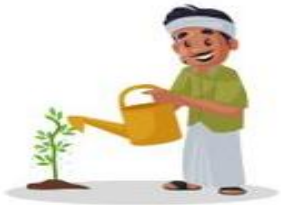

GARDENER

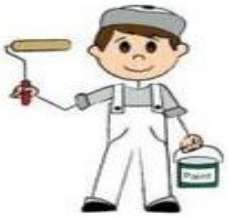

DOCTOR

FIRE FIGHTER

PAINTER

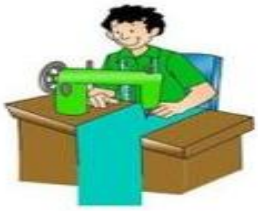

TAILOR

TEACHER

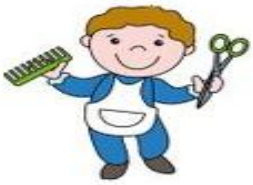

FARMER

BARBER

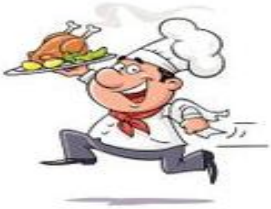

CHEF

PLUMBER

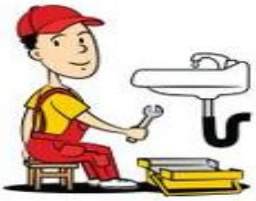

POST MAN

PLUMBER

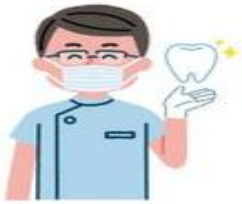

POLICE OFFICER

DENTIST

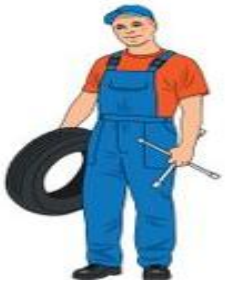

MECHANIC

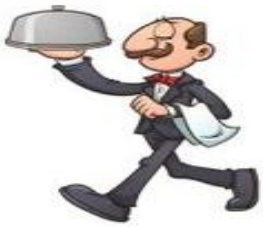

POLICE

VETERINARIAN

WAITER

➢ **Tick ( ) the correct answer.**

1.

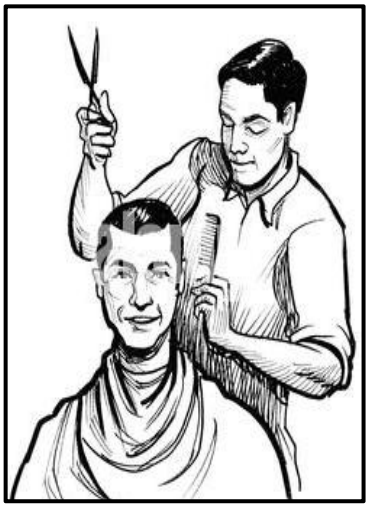

A_____cuts our hair.
   (a) cobbler
   (b) barber
   (c) milkman

2. A_____is a tool used by a barber.
   (a) scissors
   (b) pan
   (c) saw

3.

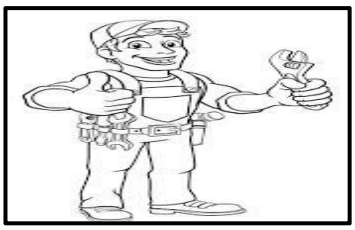

One who fixes pipes and taps is a
   (a) plumber
   (b) barber
   (c) electrician

4.

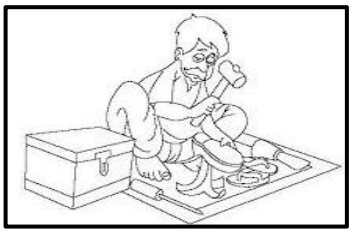

A person who mends our shoes is a_____.
   (a) tailor
   (b) cobbler
   (c) plumber

5. A person who cooks different kinds of food is called a_____.
   (a) florist
   (b) chef
   (c) tailor

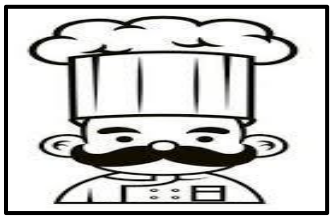

Remarks:_____ **Teacher's Sign:_____**

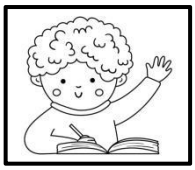

DELHI PUBLIC SCHOOL, GANDHINAGAR

Academic Session: 2024-25

WORKSHEET – 3

Name :_____ **Date : _____**

Topic: Chapter-11 (Celebrating Festivals)

A. Fill in the blanks.

1. _____ is the festival of lights.

2. _____ festivals are celebrated by the entire country.

3. People play with colours on _____.

4. Dussehra is also called _____.

5. _____ is the day when people remember the Sikh gurus.

B. Write True or False.

1. Pongal is a harvest festival celebrated in Tamil Nadu. _____

2. On Dussehra, Lord Rama returned to Ayodhya after living in exile. _____

3. Bihu is the festival of colours. _____

4. Onam is celebrated mainly in Kerala. _____

5. We sing the National Anthem on Christmas. _____

C. Tick (✓) the correct answer.

1. When do we celebrate Gandhi Jayanti?

   (a) 26th January (b) 2nd October (c) 15th August

2. Which of the following is a harvest festival?

   (a) Holi (b) Diwali (c) Bihu

3. On which of the following festivals do we make gujiya?

(a) Diwali (b) Holi (c) Dussehra

4. Which festival is celebrated around the same time as Dussehra?

(a) Durga Pooja (b) Christmas (c) Diwali

5. Who do people worship on Ganesh Chaturthi?

(a) Jesus Christ (b) Lord Ganesha (c) Goddess Durga

D. Write the names of the following festivals.

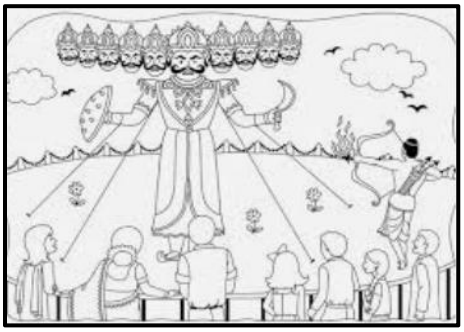

1. _____

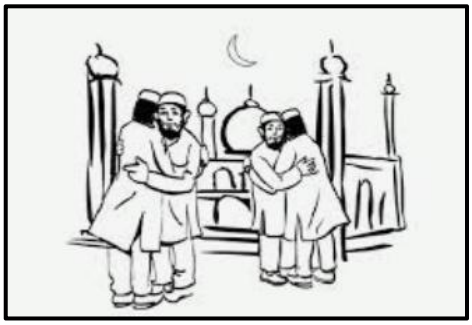

2. _____

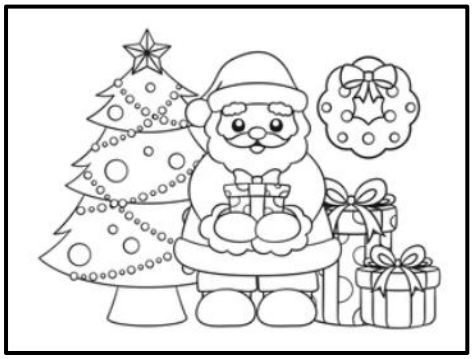

3. _____

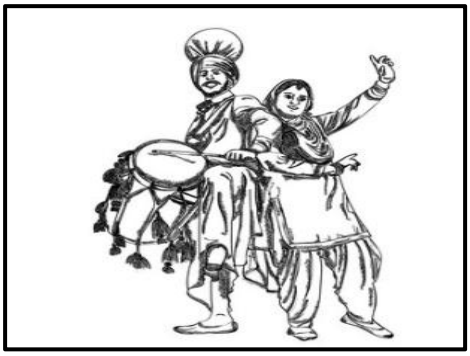

4. _____

Remarks:_____ **Teacher's Sign:_____**

DELHI PUBLIC SCHOOL, GANDHINAGAR

Academic Session: 2024-25

WORKSHEET – 4

Name :_____ **Date : _____**

Topic: Chapter – 12 (Directions, Travel and Communication)

1.

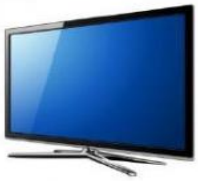

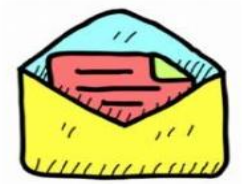

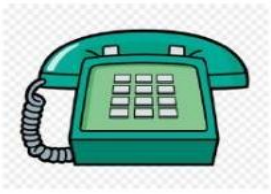

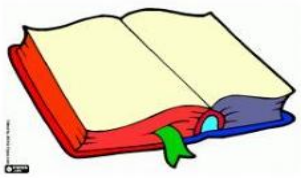

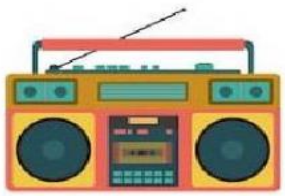

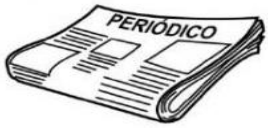

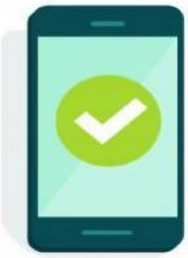

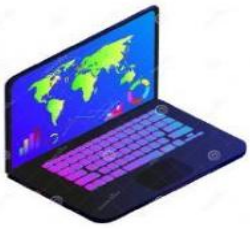

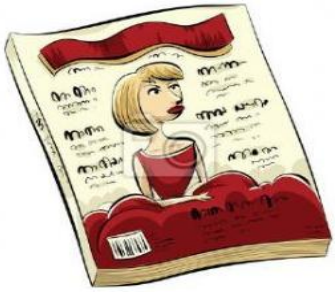

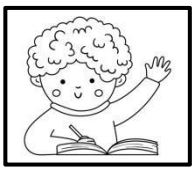

Match the following:

Mobile phone

Book

Newspaper

Magazine

Television

Radio

Telephone

Letter

Computer

DELHI PUBLIC SCHOOL, GANDHINAGAR

Academic Session: 2024-25

WORKSHEET – 5

Name :_____ **Date : _____**

Topic: Chapter-14 (The World of Plants)

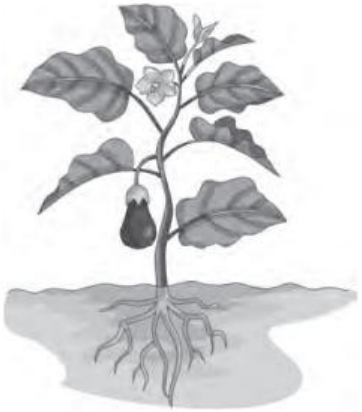

A. Observe the given picture and answer the following questions.

1. Name any three parts of the plant. _____
2. Does this plant have a fruit? Yes/No _____
3. Which part of the plant makes food? _____
4. Which part of this plant grows under the ground? _____

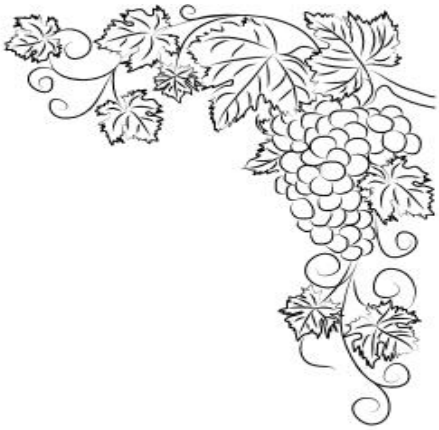

B. Colour the picture given below and answer the following questions.

1. What is the name of this plant? _____
2. Why is this plant hanging downwards? Does it need support to grow? _____

_____

3. What are these types of plants called? _____
4. Can you give an example of this type of plant that we grow at home? _____

3. Sneha's teacher tells everyone that they should grow plants and look after them. She comes and tells her mother about it. Sneha's mother tells her that they can grow indoor plants as they do not have a garden. Sneha brings some indoor plants with her mother. They get money plant and snake plant. Sneha places these plants near the window. She waters the plants regularly and takes good care of them.

1. Which type of plants was Sneha's mother ready to grow?

Ans. _____

2. Which type of plant is the money plant?

Ans. _____

3. Can money plant grow upwards by itself?

Ans. _____

4. Why do you think Sneha put her plants near the window?

Ans. _____

_____

5. Do you have any indoor plant? If yes, then name it.

Ans. _____

_____

Remarks:_____ **Teacher's Sign:_____**

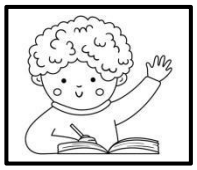

DELHI PUBLIC SCHOOL, GANDHINAGAR

Academic Session: 2024-25

WORKSHEET – 6

Name :_____ **Date : _____**

Topic: Chapter-14 (The World of Plants)

1.

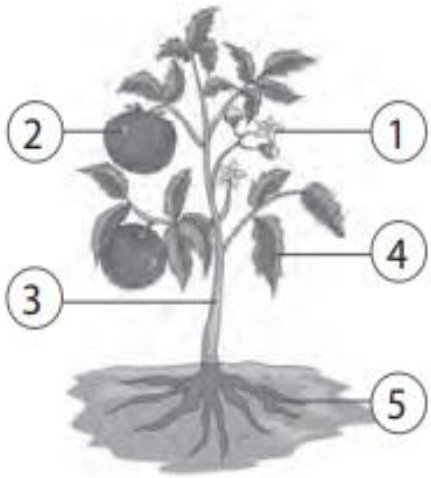

Find the names of different parts of a plant in the word search puzzle using the clues given below and fill in the blanks.

E	F	R	U	I	T	F	Y	F
D	L	C	V	E	A	U	Z	S
A	O	E	C	T	G	V	H	T
J	W	I	A	X	S	J	W	E
Q	E	L	H	F	K	O	D	M
G	R	O	O	T	S	M	M	O
P	K	R	B	N	N	N	I	L

1. I am the colourful part of a plant. _____
2. I am the fleshy part of a plant. _____
3. I grow above the ground. _____
4. I make food for the plant. _____
5. We fix the plant to the ground. _____

Remarks:_____ **Teacher's Sign:_____**

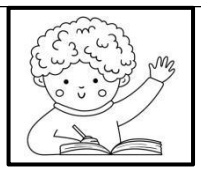

DELHI PUBLIC SCHOOL, GANDHINAGAR

Academic Session: 2024-25

WORKSHEET – 7

Name :_____ **Date : _____**

Topic: Chapter-15 (The World of Animals)

1. Read the passage and answer the following:-

Lily visits her grandparents' farm during summer holidays. They also have a dog named Jako. Grandmother gives Lily a glass of milk and two eggs to eat. Her grandmother tells her that the milk is from the cow in their farm. She then goes with her grandmother to see the cows in the farm. All the animals look neat and healthy. She notices that her grandmother takes goats to the grassy areas.

1. Name animals in the farm house.

a) _____ b) _____ c) _____

2. Which pet animal is there in the farm?

Ans._____

3. Why does the grandmother take the goats to the grassy areas?

Ans. _____

4. Name two food items made from milk.

a) _____ b) _____

5. Do your grandparents have a farm? Yes/No _____

2.

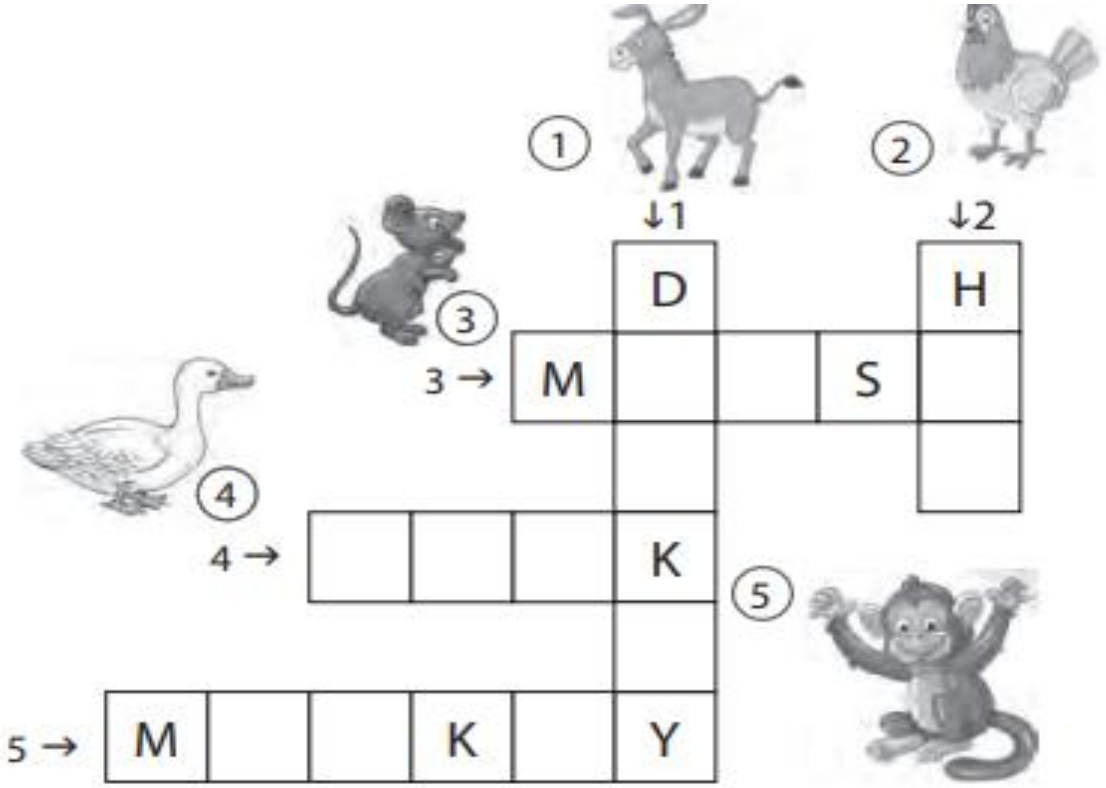

Solve the crossword puzzle using the picture clues given alongside and answer the questions that follow.

1. Which animal lays eggs? _____

2. Which is the smallest animal shown here? _____

3. Which animal is used to carry loads? _____

Remarks:_____ **Teacher's Sign:_____**

DELHI PUBLIC SCHOOL, GANDHINAGAR

Academic Session: 2024-25

WORKSHEET – 8

Name :_____ **Date : _____**

Topic: Chapter-15 (The World of Animals)

Q1.

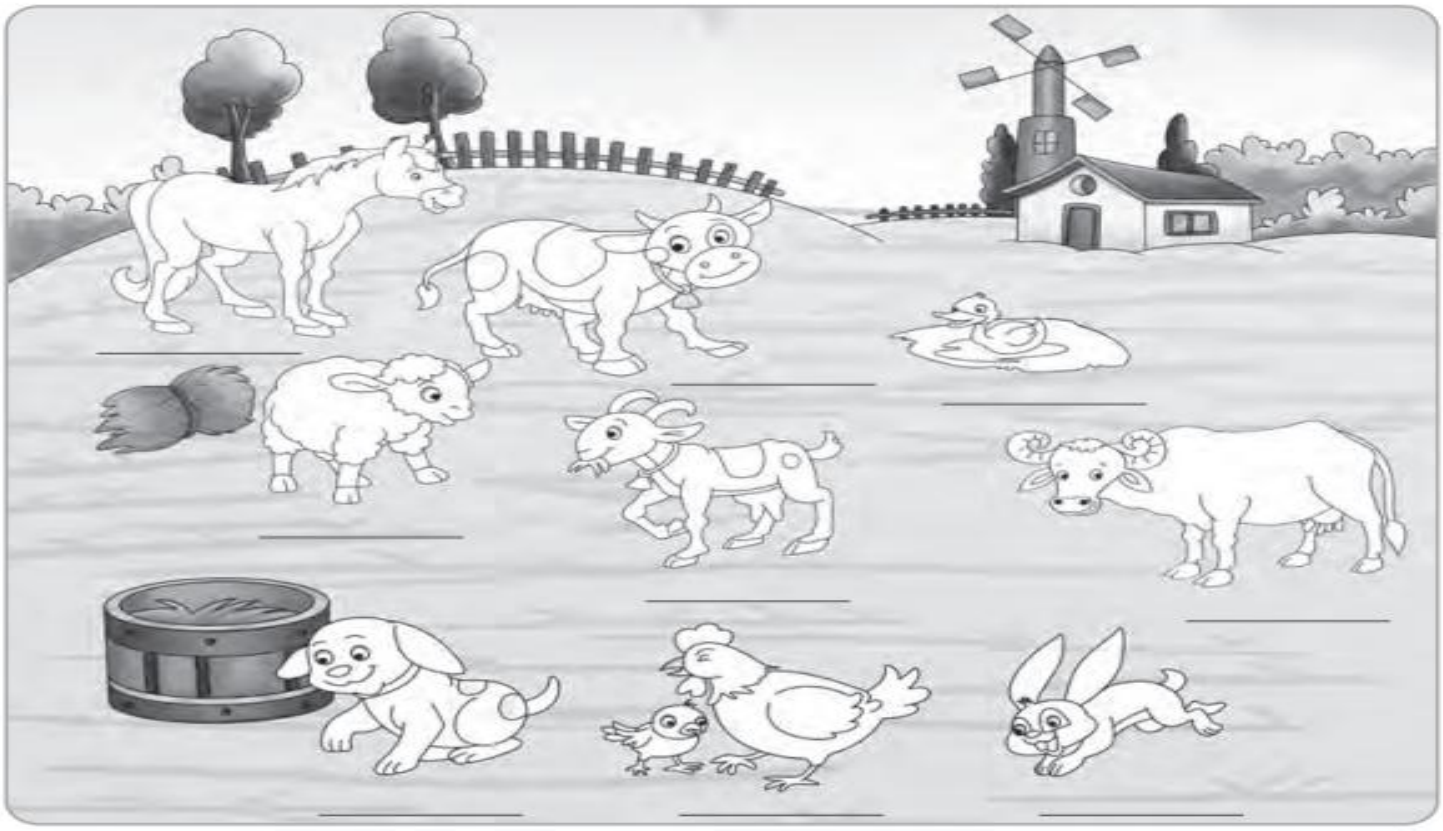

Colour the animals in the given picture and answer the following questions:

1. Which farm animal gives us eggs? _____

2. Which farm animal gives us wool? _____

3. Which farm animal gives us milk? _____

Remarks:_____ **Teacher's Sign:_____**

DELHI PUBLIC SCHOOL, GANDHINAGAR

Academic Session: 2024-25

WORKSHEET – 9

Name :_____ **Date : _____**

Topic: Chapter-17 (Air)

Q-1. Find the given words in the word search puzzle given below.

BREEZE STORM BALLOON LEAVES BOAT

C	B	R	E	E	Z	E
F	A	I	K	P	A	H
N	L	D	G	R	E	O
B	L	E	A	V	E	S
T	O	J	M	Q	L	T
B	O	A	T	U	X	O
W	N	S	Y	A	V	R
B	H	D	M	Z	C	M

Q-2. Fill in the blanks using the above words.

1. The _____ of a tree move in a breeze.

2. _____ are used to produce electricity.

3. Wind helps a _____ to sail.

Q-3. Tick (✓) the correct answer.

1. A gentle wind is called a _____.

   (a) storm (b) breeze (c) rain

2. A/The _____ causes a lot of damage.

   (a) storm (b) gentle wind (c) sun's heat

3. The _____ from factories mixes with air and makes us sick.

   (a) smoke (b) water (c) car

4. Strong moving wind is called _____.

   (a) breeze (b) rain (c) storm

5. Which of the following is not a property of air?

   (a) Air has direction (b) Air has speed (c) Air is not useful

6. Air cannot be _____ but it can be _____.

   (a) felt, seen (b) heated, cooled (c) seen, felt

Remarks: _____ **Teacher's Sign**:_____

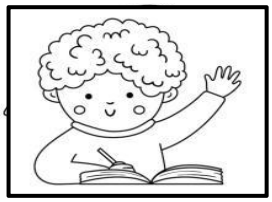

DELHI PUBLIC SCHOOL, GANDHINAGAR

Academic Session: 2024-25

WORKSHEET – 10

Name :_____ **Date :** _____

Topic: Chapter- 18 (Water)

1. Unscramble the words to know the ways by which groundwater is pumped out.

a) TEBU LEWL DNAH UPMP _____ _____

b) Name the animals that live in water.

_____

c) Do these animals breathe in water? Yes/No

d) Name any two water bodies.

Ans. (a) _____ (b) _____

2. Tick (✓) the correct answer.

1. We should _____ water before drinking.

(a) cool (b) boil/filter (c) warm

2. Which of the following is not a source of water?

(a) Pond (b) Desert (c) River

3. _____ is clean and pure water for drinking.

(a) Rainwater (b) Surface water (c) Groundwater

4. Which of the following cannot be used to store water?

(a) Tank (b) Bucket (c) Lunch box

Remarks: _____ **Teacher's Sign:** _____

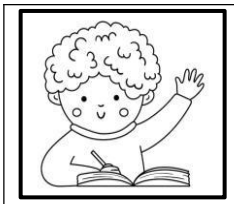

DELHI PUBLIC SCHOOL, GANDHINAGAR

Academic Session: 2024-25

WORKSHEET – 11

SUBJECT ENRICHMENT ACTIVITY – 1 (10 marks)

Name :_____ **Date : _____**

QI. Tick (✓) the correct answer. **(5 marks)**

1. Which of the following is a national festival?

   a. Gurpurab b. Gandhi Jayanti c. Diwali

2. Where do we go when we fall sick?

   a. Market b. Fire Station c. Hospital

3. Where do we play musical instruments?

   a. Musical room b. Playground c. Art room

4. Which of the following things should we not touch?

   a. Doll b. Stove c. Pool

5. Which of the following means of transport is used in water?

   a. Train b. Helicopter c. Streamer

QII. Give two examples of each of the following. **(3 marks)**

1. Religious festivals _____ _____

2. Directions _____ _____

3. Services in a neighbouhood _____ _____

QIII.

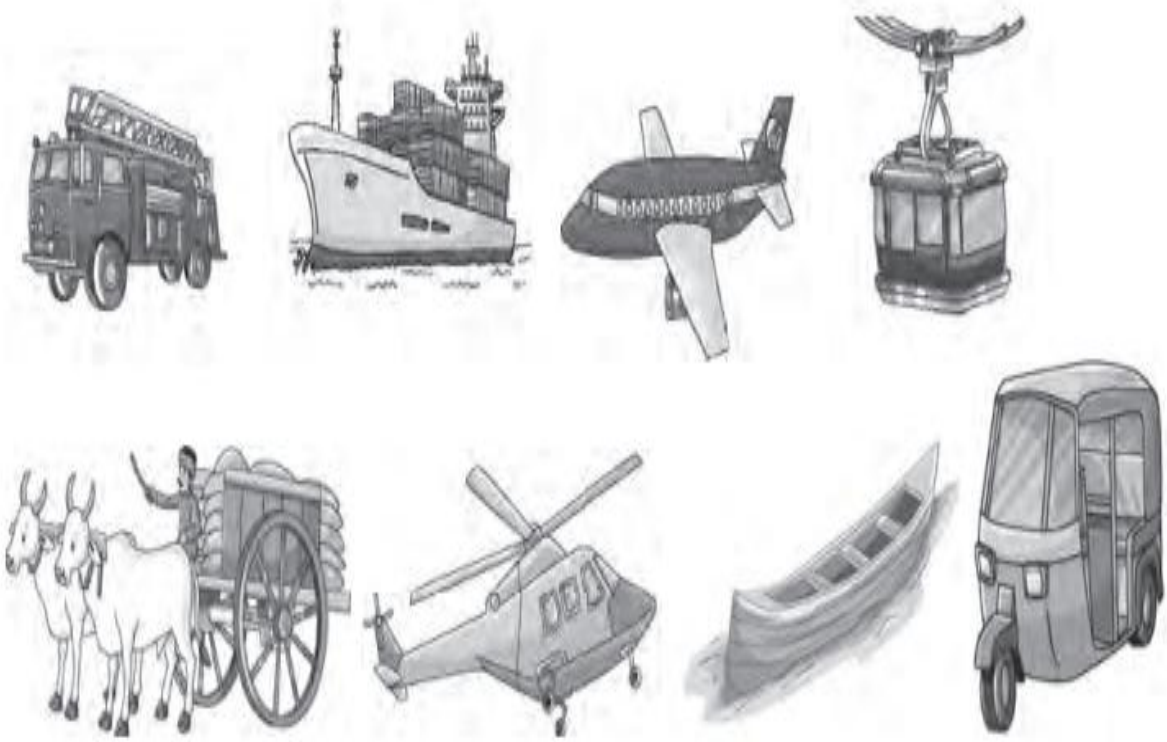

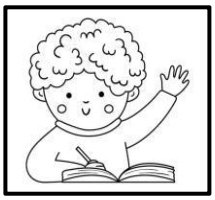

Write the names of the following means of transport in the correct columns. (2 marks)

Land Transport	Air Transport	Water Transport	Special Vehicles

Remarks:_____ **Teacher's Sign:_____**

DELHI PUBLIC SCHOOL, GANDHINAGAR

Academic Session: 2024-25

WORKSHEET – 12

(CBE BASED) (10 marks)

Name :_____ **Date : _____**

1.

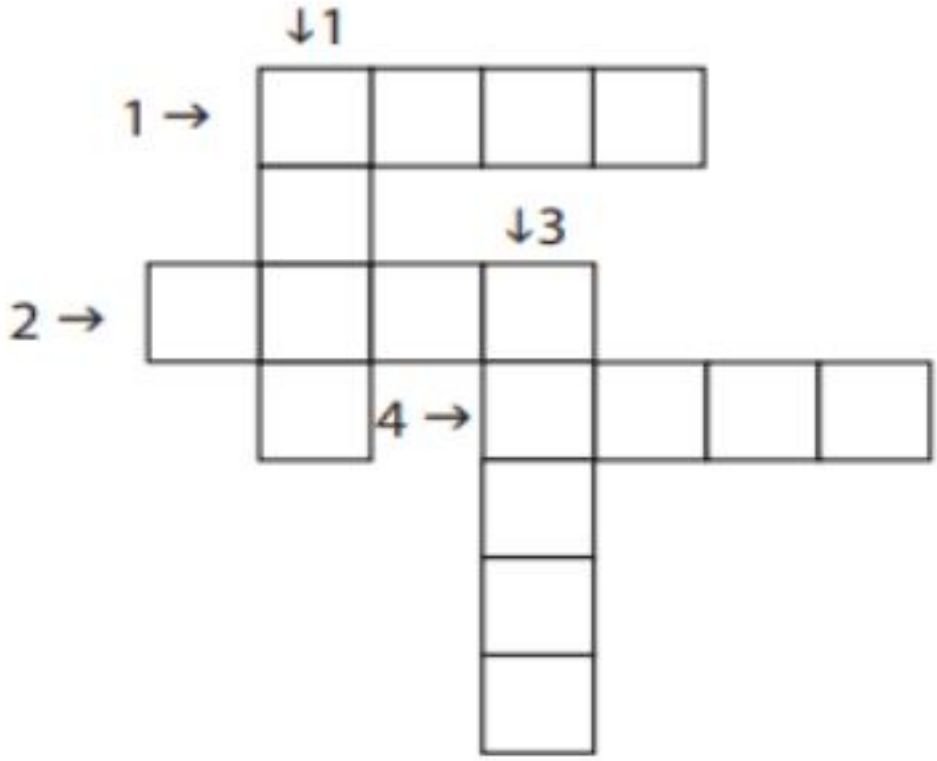

Complete the crossword puzzle using the given hints. **(5 marks)**

ACROSS 1. It carries minerals and water to all parts of the plant.

2. It makes food for the plant.

4. It fixes a plant to the ground and provides support.

DOWN 1. It is the part of a plant that grows into a new plant.

3. It is the fleshy part of a plant that has seeds

2.

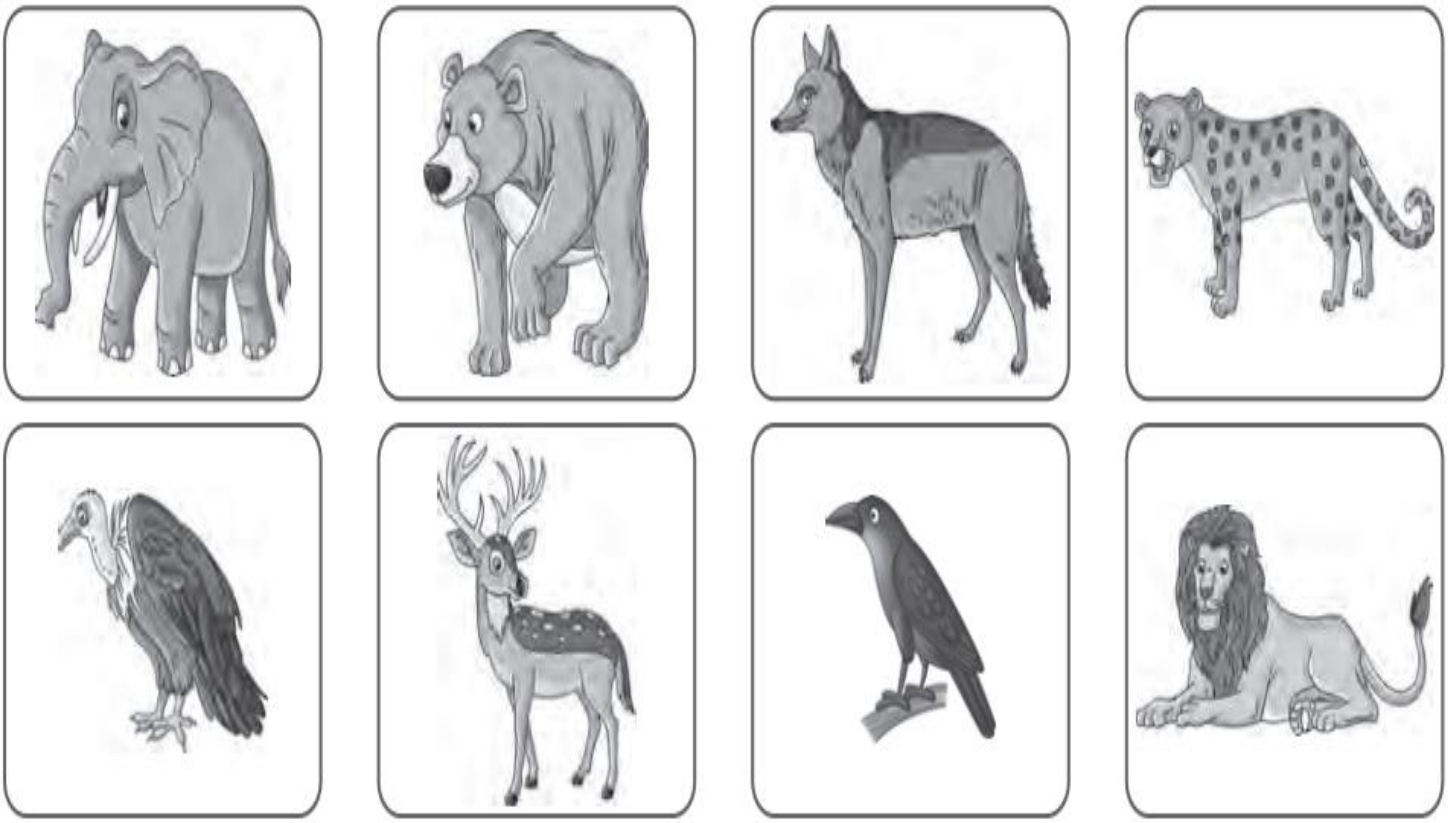

Name and classify the following animals based on the food they eat. **(2 marks)**

(crow, elephant, deer, lion, vulture, bear, leopard, fox)

Herbivores	Carnivores	Omnivores	Scavangers

3. Fill in the blanks. **(3 marks)**

1. _____ are called the kitchen of the plants.

2. We get _____ from a rubber tree.

3. A rabbit's hole is called a _____.

Remarks:_____ **Teacher's Sign:_____**

DELHI PUBLIC SCHOOL, GANDHINAGAR

Academic Session: 2024-25

WORKSHEET – 13

Name :_____ **Date : _____**

Topic: Chapter- 18 (Water)

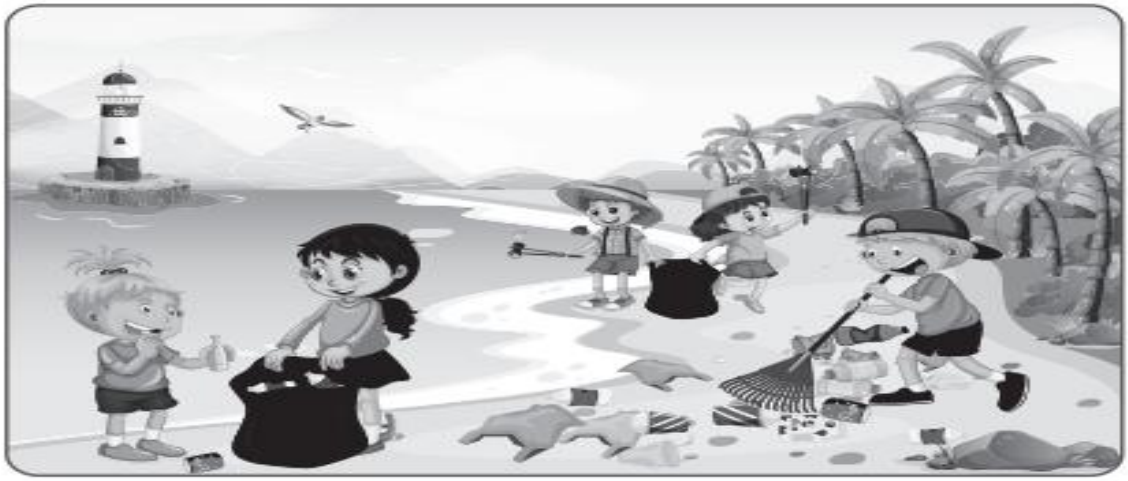

- Kiara's teacher talks about keeping the water bodies clean. She tells her students that we should not throw garbage in a river, pond or beach. We must help others to keep the water bodies clean. Kiara tells her friends about it. All of them decide to clean the beach near their homes. On Sunday, Kiara and her friends, along with their parents, go to clean the beach. Everyone is happy while doing this act.

1. What did Kiara and her friends do on Sunday?

Ans. _____

2. Is it a good act to clean a beach? Yes/No

3. Why should we not throw garbage in a river?

Ans. _____

4. Have you ever thrown waste in a water body? Yes/No

Remarks:_____ **Teacher's Sign:_____**

Delhi Public School, Gandhinagar (2024-25)

Class: II	Evs Model Paper P.T-2	Date:
Time: 1 hour		M. Marks: 20

Name: Sec: Roll No:

I. Choose the correct option.(CBE BASED) **(10 marks)**

1. Denny and his family are going to their relatives in December to celebrate_____.

a) Eid-ul-fitr b) Christmas

c) Diwali d) Holi

2. If Rani wants to travel from Gandhinagar to Delhi by bus, who will help her to reach bybus?

a) plumber b) mason

c) carpenter d) bus driver

3. Hiya is going to have dinner with her family. She will go to a _____ for the dinner.

a) auto stand b) playground

c) restaurant d) road

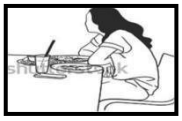

4. Ram loves to see butterflies. Where can he see them?

a) in the garden b) in the shop

c) in the bank d) in the bus stop

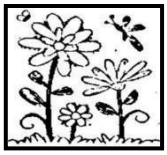

5. Madhav is flying a kite, suddenly the wind blows very fast. Very strong wind is called _____.

a) breeze b) storm

c) gale d) rain

6. I am from Tamil Nadu and we celebrate Pongal to thank the_____.

a) Ganesh God b) Sun God

c) Lakshmi Goddess d) Durga Goddess

7. My friends and I are cleaning the garden by picking up the leaves fallen from trees.Leaves are a part of_____.

a) root b) soil

c) flower d) plant

8. Unscramble the words given below to get the word of the animal which eats the flesh ofother animals - GERTI

a) ERTIG b) REGIT

c) TIGER d) GITER

9. I am a National festival of India. I fall on 15th August every year. Who am I?

a) Diwali b) Independence Day

c) Gandhi Jayanti d) Republic Day

10. To post a letter and get some stamps, Aman will go to the_____.

a) airport b) shop

c) garden d) post office

II. Fill in the blanks. **(3 marks)**

1. _____ are used by the soldiers to travel under water.

2. A_____makes furniture.

3. Bihu is celebrated by the people of_____.

III. Write True or False for the following statements. **(1 mark)**

a) We use air transport to travel under water._____.

b) Onam is celebrated in West Bengal. _____

IV. Give two examples. **(2 marks)**

1. Our helpers.

a) _____ b) _____

2. Religious festivals.

a) _____ b) _____

V. Answer the following questions. **(2 marks)**

1. What do we do on Republic Day?

Ans._____

_____

2. What is the work of a barber?

Ans. _____

_____

VI. Draw, label and colour the following. **(2 marks)**

1. Any one festival.
2. Any one tool used by a helper.

Remarks:_____ **Teacher's Sign:_____**

Delhi Public School, Gandhinagar

Annual Examination (2024-25)

Class: II	**EVS Model Paper for Annual Examination**	**Date:**
Time: 2 hours		**M.Marks: 40**

Name:_____**Sec:**_____**Roll No.:** _____

Q1. Choose the correct options: **(20x1=20)**

1. Moving air is called_____.

a) wind b) The Sun c) river

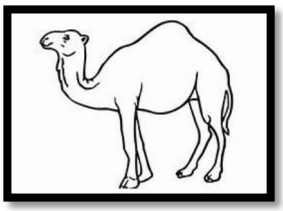

2. Which of the following animals is used for carrying loads?

a) Monkey b) Camel c) Cow

3. Which of the following is not a source of water?

a 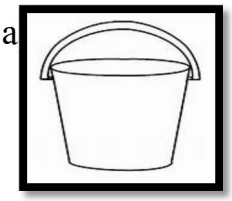

b) 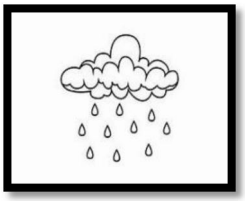

c) 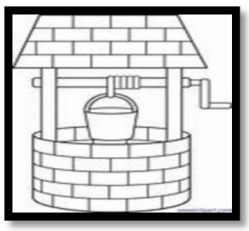

4. An_____ is used to take sick people to a hospital.

a) ambulance b) fire engine c) cable car

5. The plants with thin green and soft stem are called _____.

a) herbs b) trees c) shrubs

6. The direction that face each other are called _____ .

a) opposite direction b) map c) communication

7. We add _____to add taste, aroma and colours to the food.

a) spices b) water c) salt

8. A rabbit's hole is called_____.

a) shed b) kennel c) burrow

9.

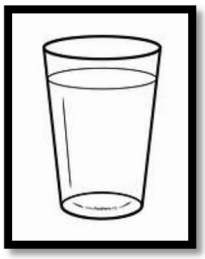

We need _____to breathe.

a) water b) air c) sand

10. We should drink _____water to remain fit and healthy.

a) dirty b) clean c) none

11.We can make the air around us clean by _____.

a) planting more trees

b) cooking

c) studying

12. When air moves at a very high speed,it is called a _____.

a) storm b) river c) ocean

13. Some insects and birds fly in the air with the help of their_____.

a) 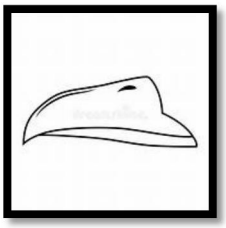

b) 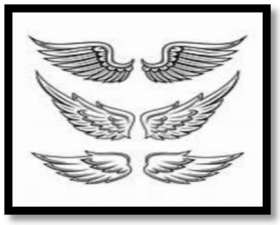

c) 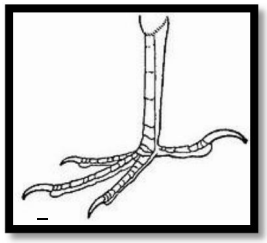

14. Animals that eat both plants as well as flesh of other animals are called _____.

a) omnivores b) carnivores c) herbivores

15. _____is made from dry leaves.

a) Compost b) rubber c) gum

16. Some water seeps into the ground. They are called _____

a) Ground water b) sea c) river

17.Plants need water for making food by _____.

a) Photosynthesis b) potato c) cooker

18.Animals like sheep, goats and rabbits have soft hair on their body called_____.

a) Fur b) fir c) leg

19. We get paper from the plum of _____tree.

a) mango b) neem c) bamboo

20. Trains that carry people are called _____.

a) goods train b) passengers train c) bullock cart.

QII. Fill in the blanks **(6x½=3)**

1. _____(stem/leaves) are called the kitchen of the plants.

2. We should never throw_____in the water bodies. (garbage/water)

3.We can easily fly kites on a _____ day. (windy/calm)

4. A train has many _____(ships/coaches).

5. Wild animals live in _____. (farm/ forest)

6. _____ are used to produce electricity. (Air/Soil)

QIII. Write True or False for the following statements: **(4x½=2)**

1. Close the tap when they are not in use. _____

2. Shrubs are bigger than the trees. _____

3. Air can blow in any direction. _____

4. A fire engine is used to put out fires. _____

QIV. Give two examples for the following. **(6x½=3)**

1. Special vehicles.

a._____b. _____

2. Different means of communication.

a._____ b. _____

3. Example of omnivores.

a._____b. _____

QV. Who am I? **(6x½=3)**

1. I am a product obtained from milk.

Ans._____

2. I am the air that blows gently.

Ans._____

3. I am the soft air on the animals like sheep, goat, rabbit and yak.

Ans._____

QVI. Answer the following questions. **(5x1=5)**

1. How can tap water be cleaned at home?

Ans._____

_____

_____

2. How can we know the direction of a wind?

Ans. _____

_____

_____

3.Why can't we keep wild animals at home?

Ans. _____

_____

_____

4. What do engines of vehicles use to run on the road?

Ans. _____

_____

_____

5. What are the functions of roots of a palnt?

Ans. _____

_____

_____

Q.VII Draw, label and colour the following. (4x1=4)

1. Any two sources of water.

2. Any two plants from which we get oil.

Remarks:_____ **Teacher's Sign:_____**