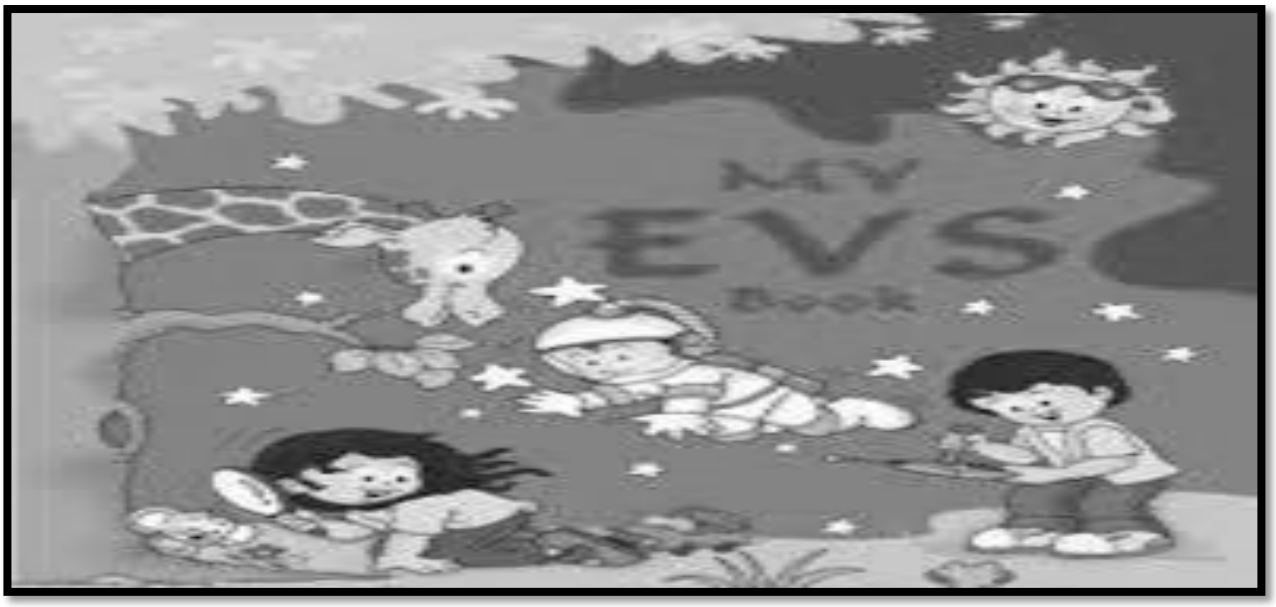

EVS

Student's Buddy

Class - I

Term - I

(Session -2024-25)

SUBJECT: EVS SYLLABUS 24-25

Subject: EVS

Month	Topics	Activities
April/ May	Ch-1 About Me Ch-2 My Body Ch-3 Looking after My Body	1."Identity card"- Students will prepare their own ID card. 2. " Good Touch & Bad Touch"- Role play and video showing. 3. " Looking after My Body" - Yoga (Will do Surya Namaskar)
June	Ch-4 Clothes We Wear Ch-5 Food We Eat	1. "My Clothes" - Puppet making with different materials of clothes. (AIL 1) 2. " Food we eat" - Healthy Lunch Day .
July	Ch-6 Safety Rules Ch-7 My Family	1. "Safety First" - Students will make their First Aid Kit. 2." Happy Family" Students will make their family tree in scrap books.
PT- I Syllabus Ch-1 About Me , Ch- 2 My Body, Ch-3 Looking after My Body, Ch- 4 The Clothes We Wear		
August	Ch- 8 We Need Shelter Ch-9 Our Neighbourhood	1. " Map my World" - Students will make a map in a scrapbook showing their neighbourhood. SEA 1
September	Revision	
Half-Yearly Examination Ch-5 Food We Eat, Ch-6 Safety Rules, Ch-7 My Family, Ch-8 We Need Shelter, Ch-9 Our Neighbourhood		
October	Ch-10 My School Ch-11 People Who help Us	1."A Walk Through The School" - Students will take a visit to the school.bring their 2. "Thanks Giving" - Students will make a thank you card to thank all helpers of school. AIL 2
November	Ch-12 Festivals We Celebrate Ch-13 Travelling is Fun	1. " How I want to Travel" - Students will bring their favourite toy vehicle and talk about their travelling wish or past experience. SEA - 2
December	Ch-14 The World of Plants Ch-15 The World of Animals	1. " My Garden" - Students will classify different plants in proper groups.
PT- II Syllabus Ch-10 My School, Ch-11 People Who help Us, Ch-12 Festivals We Celebrate, Ch-13 Travelling is Fun		
January	Ch-16 Water and Air Ch-17 Weather	1. "Save Water"- Students will make a poster with a slogan.
February	Ch-18 In the Sky	1."The Rise to The Set" - Students will draw and colour their daily routine from morning to night.
Annual Examination Ch-6 Safety Rules, Ch-7 My Family, Ch-14 The World of Plants Ch-15 The World of Animals, Ch-16 Water and Air, Ch- 17 Weather, Ch-18 In the Sky		

DELHI PUBLIC SCHOOL, GANDHINAGAR
ACADEMIC SESSION 2024-25
WORKSHEET – 1

Ch-1 About Me

Name: _____ Roll No. _____ Date: _____

I.

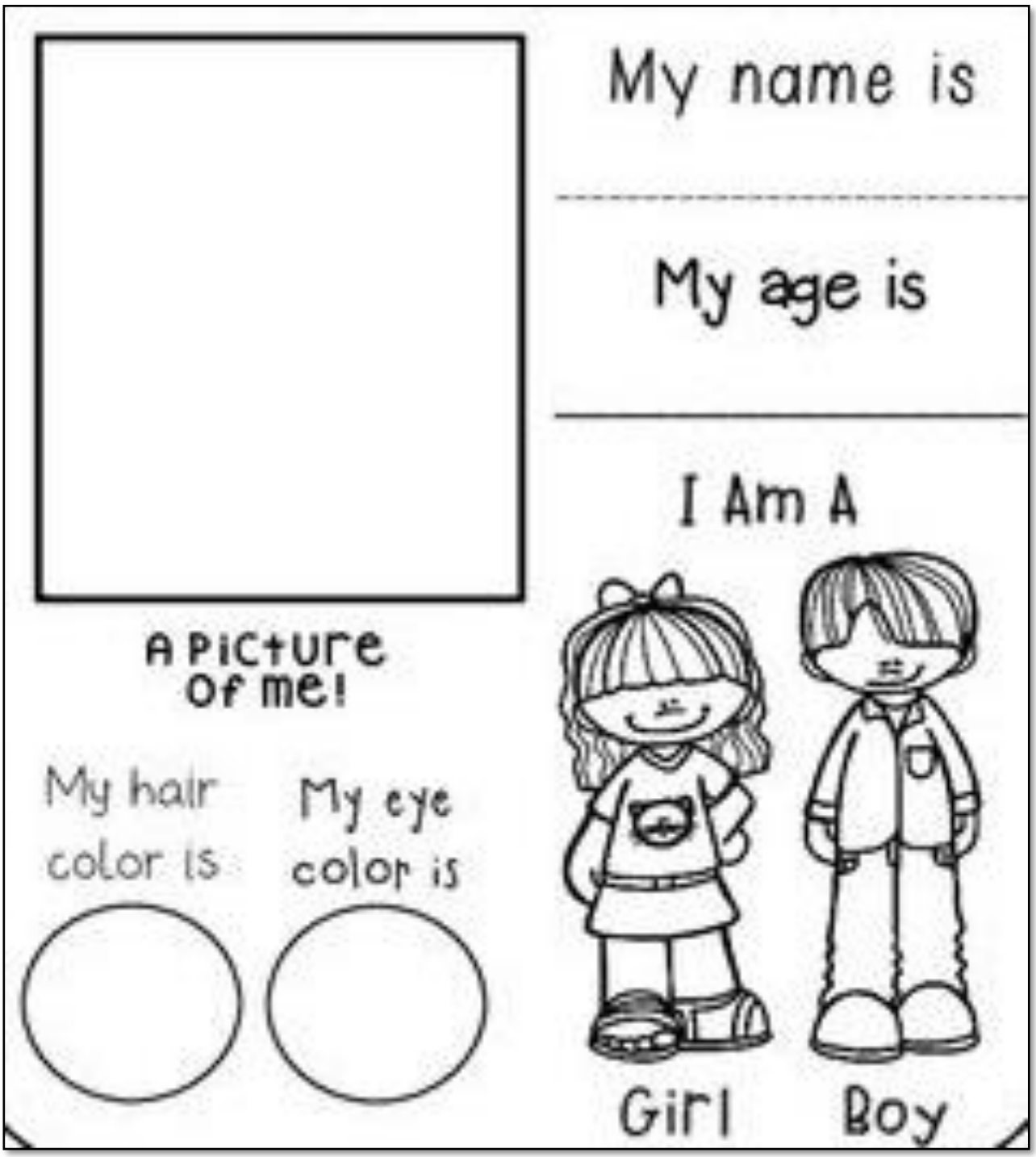

All about yourself: Fill your details and colour the picture.

DELHI PUBLIC SCHOOL, GANDHINAGAR
ACADEMIC SESSION 2024-25
WORKSHEET – 2

Topic: Chapter 2. Human Body

Name: _____ Roll No. _____ Date: _____

I.

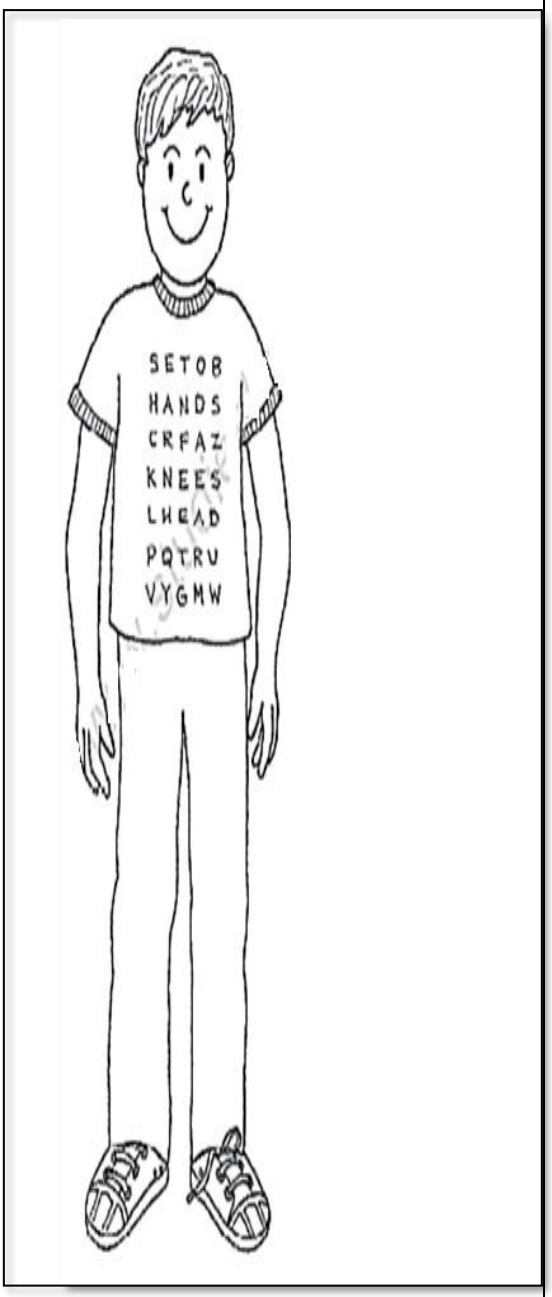

Solve the riddles:(With the help of word clue given in the picture)

1. My woollen cap keeps it warm. (name the part of body)

Ans. _____

2. I have two of these, I can clap and write with them.

Ans. _____

3. When bells make sound, I can hear with them.

Ans. _____

4. I bend on them to walk and play.

Ans. _____

DELHI PUBLIC SCHOOL, GANDHINAGAR
ACADEMIC SESSION 2024-25
WORKSHEET – 3

Ch-3 Looking After My Body

Name: _____ Roll No. _____ Date: _____

Q. I.

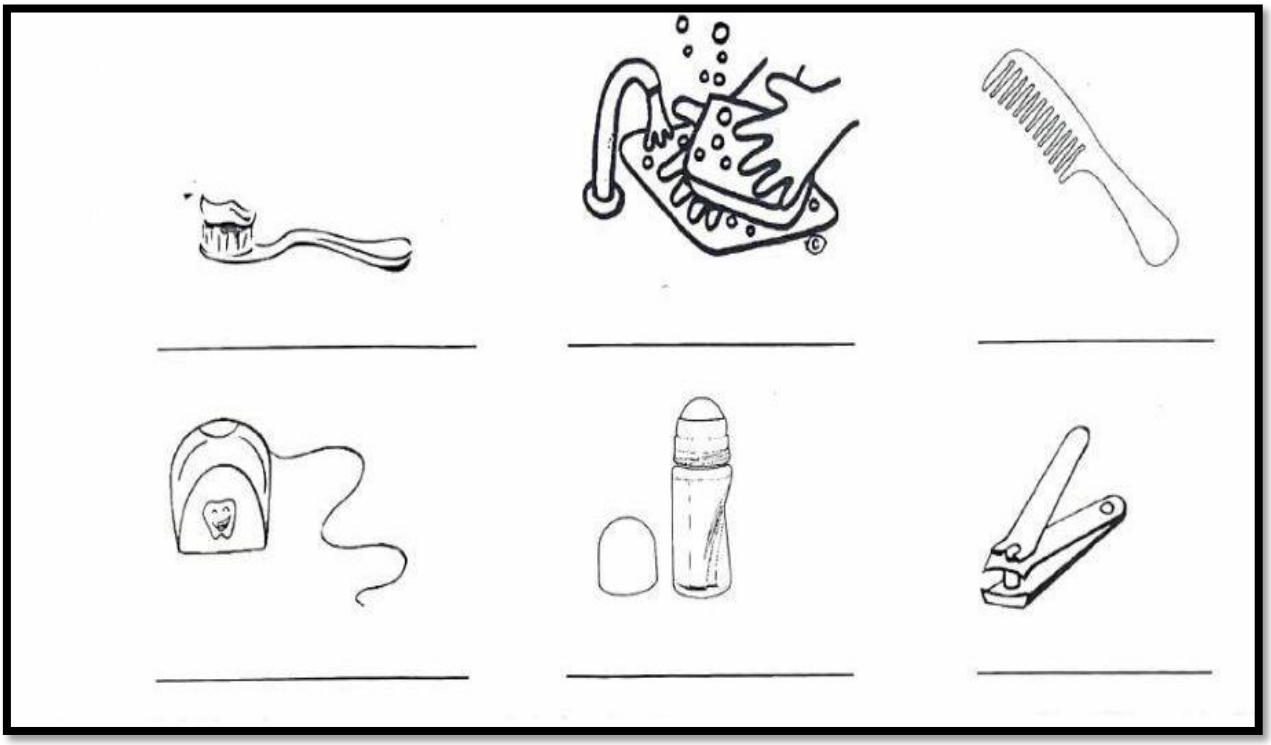

There are some pictures of healthy habits given in the box. Colour the pictures and write the name of the things used to keep our body clean.

Q. II. Look at pictures and unscramble the words which helps us to keep our body healthy and fit.

1. 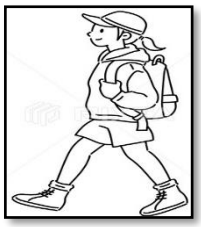 awlk _____

2. 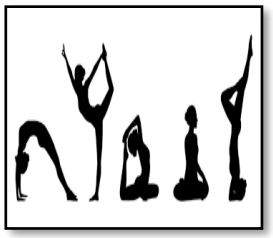 ogya _____

3. 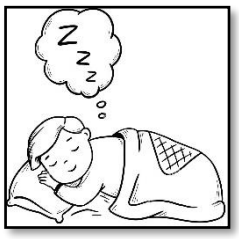 leeps _____

4. 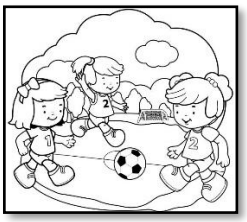 yalp _____

DELHI PUBLIC SCHOOL, GANDHINAGAR
ACADEMIC SESSION 2024-25
WORKSHEET – 4

Ch-4 Clothes We Wear

Name: _____ Roll No. _____ Date: _____

Q.I Find the clothes in the box.

Socks , Kurta , Skirts , Trouser , Sweater , Jacket , Saree , Frock

T	B	T	**S**	R	C	V	C
R	N	Q	W	**J**	G	E	F
O	V	A	E	A	O	S	R
U	**S**	Z	A	C	A	T	O
S	O	H	T	K	S	T	C
E	C	J	E	E	S	C	K
R	**K**	U	R	T	A	T	G
Q	S	S	E	N	R	V	P
S	K	I	R	T	E	O	D
J	R	L	M	W	E	P	U

Q.II

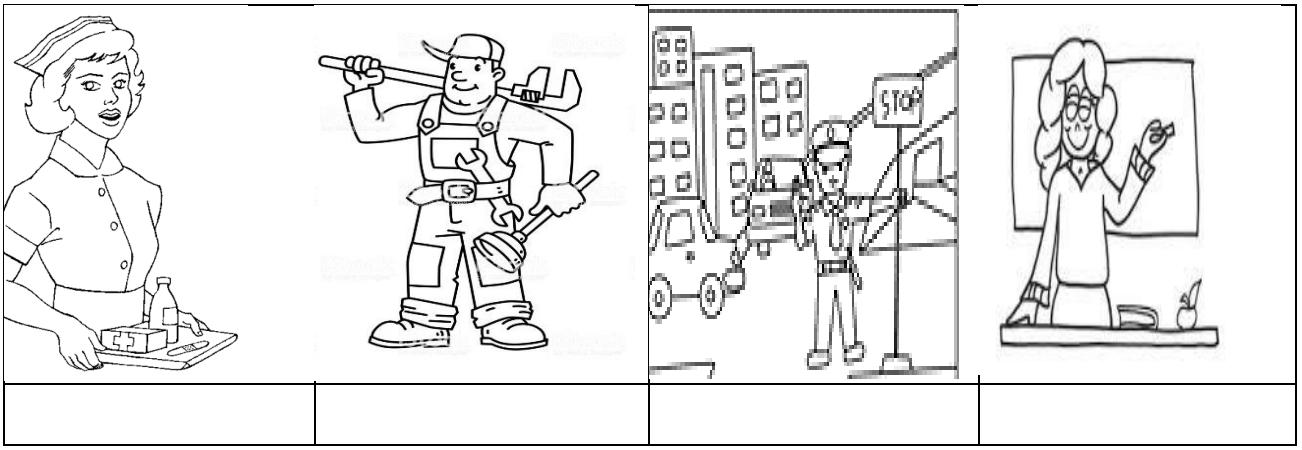

Colour the picture and write the name of their profession-

DELHI PUBLIC SCHOOL, GANDHINAGAR
ACADEMIC SESSION 2024-25
WORKSHEET – 5

Ch-5 Food We Eat

Name: _____ Roll No. _____ Date: _____

Q.I Write examples of the parts of plants that we eat in the columns given below.

Seeds	Roots	Stems	Leaves	Flowers	Fruit

Q.II

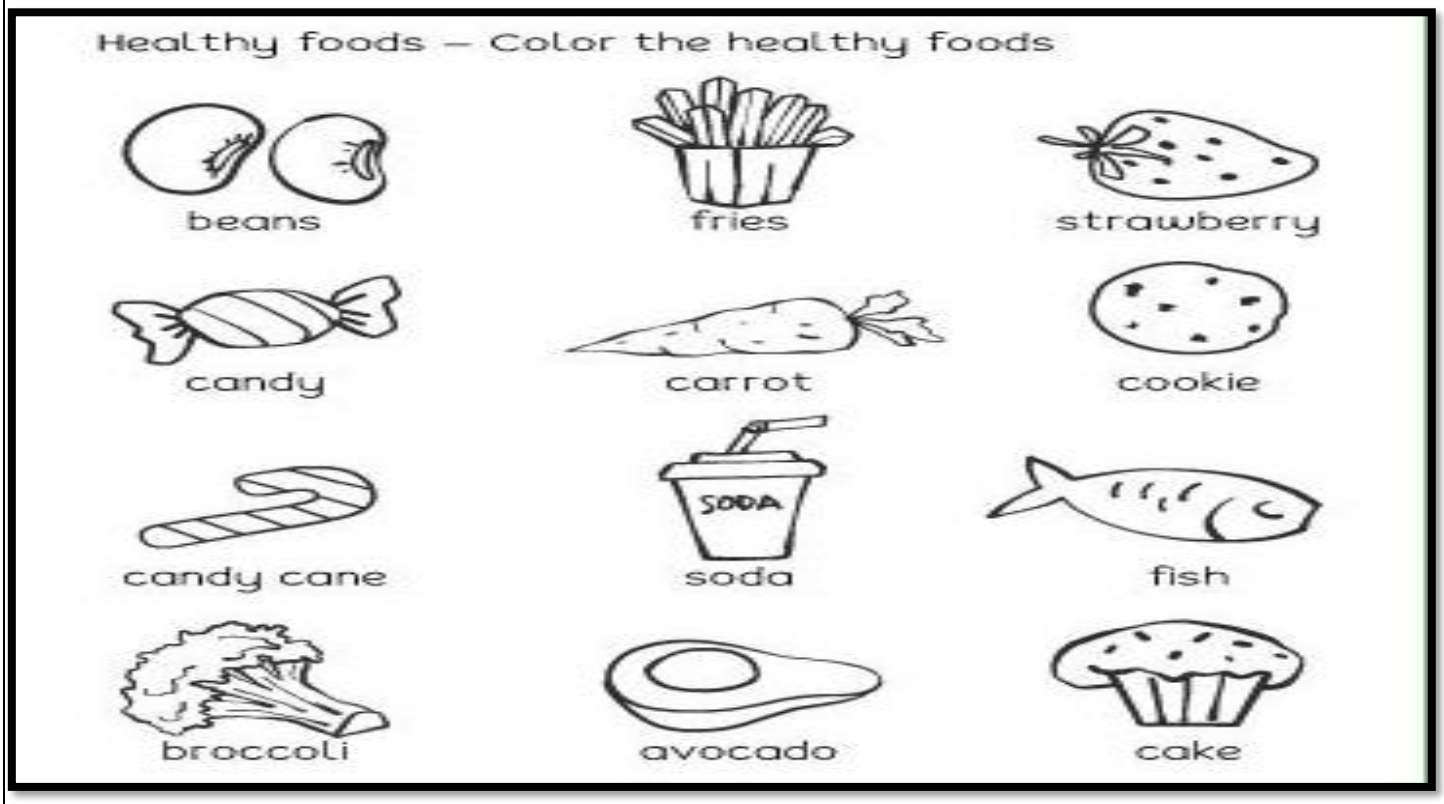

Write 'H' for healthy food items and 'U' for unhealthy food items.

DELHI PUBLIC SCHOOL, GANDHINAGAR
ACADEMIC SESSION 2024-25
WORKSHEET – 6

Ch-6 Safety Rules

Name: _____ Roll No. _____ Date: _____

Q. I

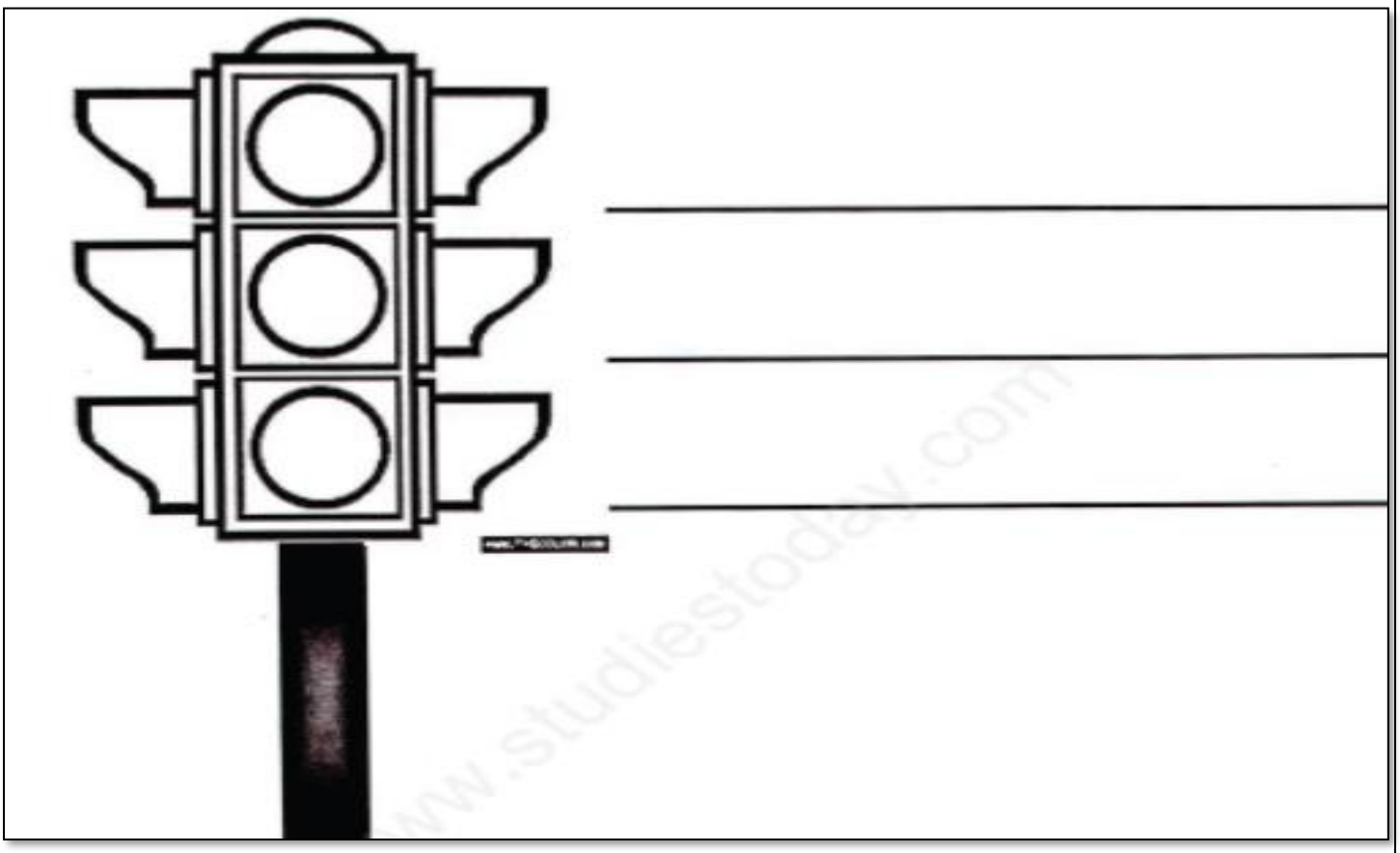

Colour the traffic signal lights and write what each colour indicate with given options.
(Says no Go Ready)

Q. II Write two safety rules you should follow when you board the bus.

Ans. 1._____

2. _____

DELHI PUBLIC SCHOOL, GANDHINAGAR
ACADEMIC SESSION 2024-25
WORKSHEET – 7

Ch-7 MY Family

Name: _____ Roll No. _____ Date: _____

Q. I

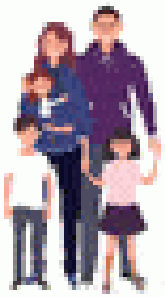

Complete the word puzzle with the clues given below.

d	j	x	z	n	n	f	m	f	y
u	g	w	b	r	o	t	h	e	r
n	d	s	i	s	t	e	r	b	y
c	w	y	f	i	b	a	b	y	s
l	c	e	s	c	o	u	s	i	n
e	v	d	g	h	o	a	k	h	g
a	z	a	s	i	z	z	w	p	i
u	f	d	j	z	q	d	b	a	c
n	m	o	m	g	v	d	b	q	z
t	f	y	y	q	c	s	g	y	f

sister cousin baby mom
aunt dad brother uncle

Q. II

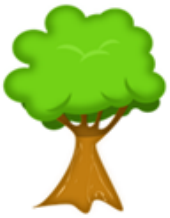

Complete the Family Tree

My Family Tree

Complete the family tree with photographs or hand-drawn pictures.

My Grandpa | My Grandma | My Grandpa | My Grandma

My Dad | My Mom

My Sister | Me | My Brother

DELHI PUBLIC SCHOOL, GANDHINAGAR
ACADEMIC SESSION 2024-25
WORKSHEET – 8

Ch-8 We Need Shelter

Name: _____ Roll No. _____ Date: _____

Q. I **Write the name of the houses from the words below given in the box.**

Igloo Houseboat Bungalow Hut Stilt House Apartment Caravan Tent

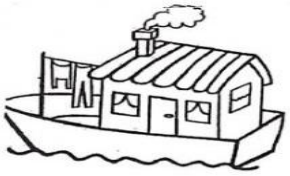

_____

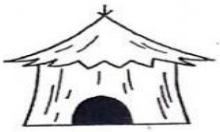

_____

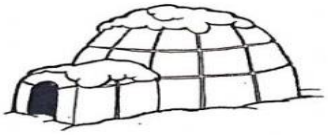

_____

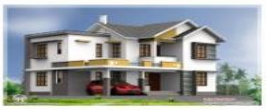

_____

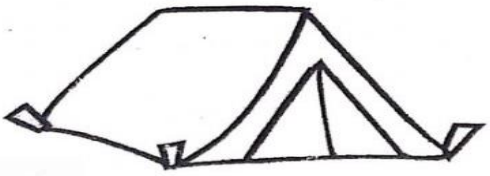

_____

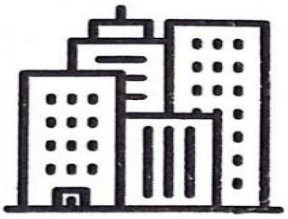

_____

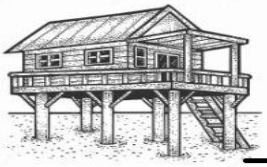

_____

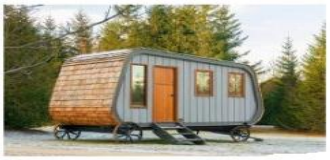

_____

Q. II Draw and colour a house in which you wish to live.

DELHI PUBLIC SCHOOL, GANDHINAGAR
ACADEMIC SESSION 2024-25
WORKSHEET – 9

Ch-9 Our Neighbourhood

Name: _____ Roll No. _____ Date: _____

Q.I Colour the given pictures and write the name of these neighbourhood:-

book store,fire station, bank, hospital, police station, park, school, railway station, market

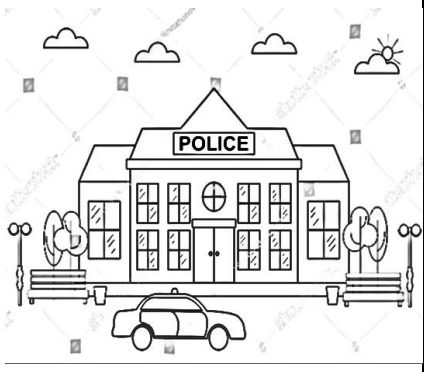	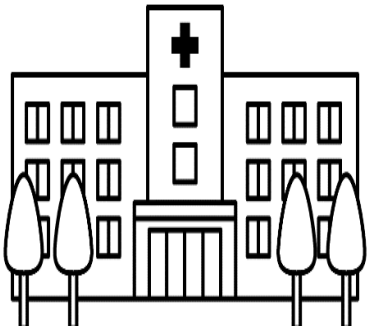	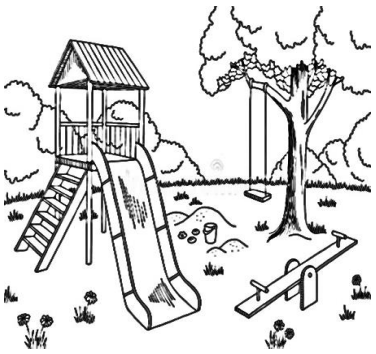
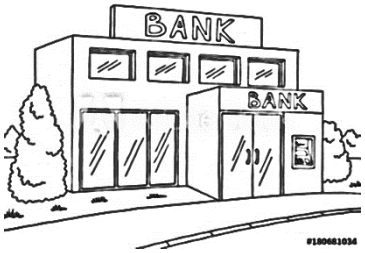	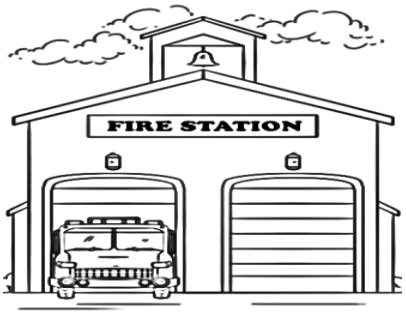	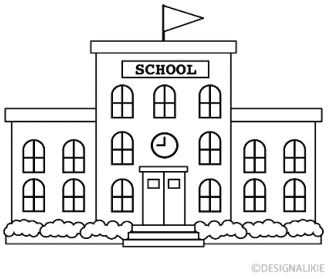
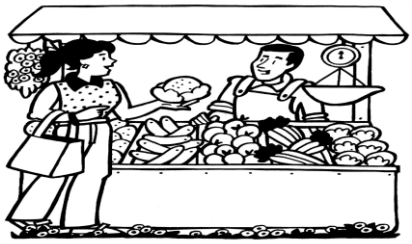	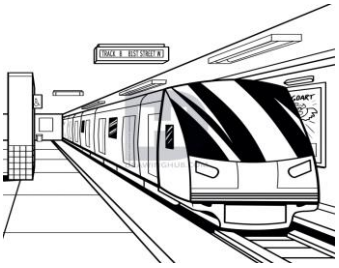	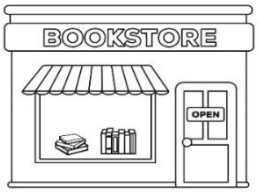

DELHI PUBLIC SCHOOL, GANDHINAGAR
ACADEMIC SESSION 2024-25
TERM I SEA-1

Name: _____ Roll No. _____ Date: _____

Q.I Fill in the blanks.

1. **The name of my society is _____.**
2. **There is a _____ near my house.**
3. **I like to go to the _____ everyday.**
4. **I wish if there was a _____ in my neighbourhood.**

Q.II Draw and colour your neighbourhood.

DELHI PUBLIC SCHOOL, GANDHINAGAR
ACADEMIC SESSION 2024-25
TERM I AIL -1

Name: _____ Roll No. _____ Date: _____

Q. I

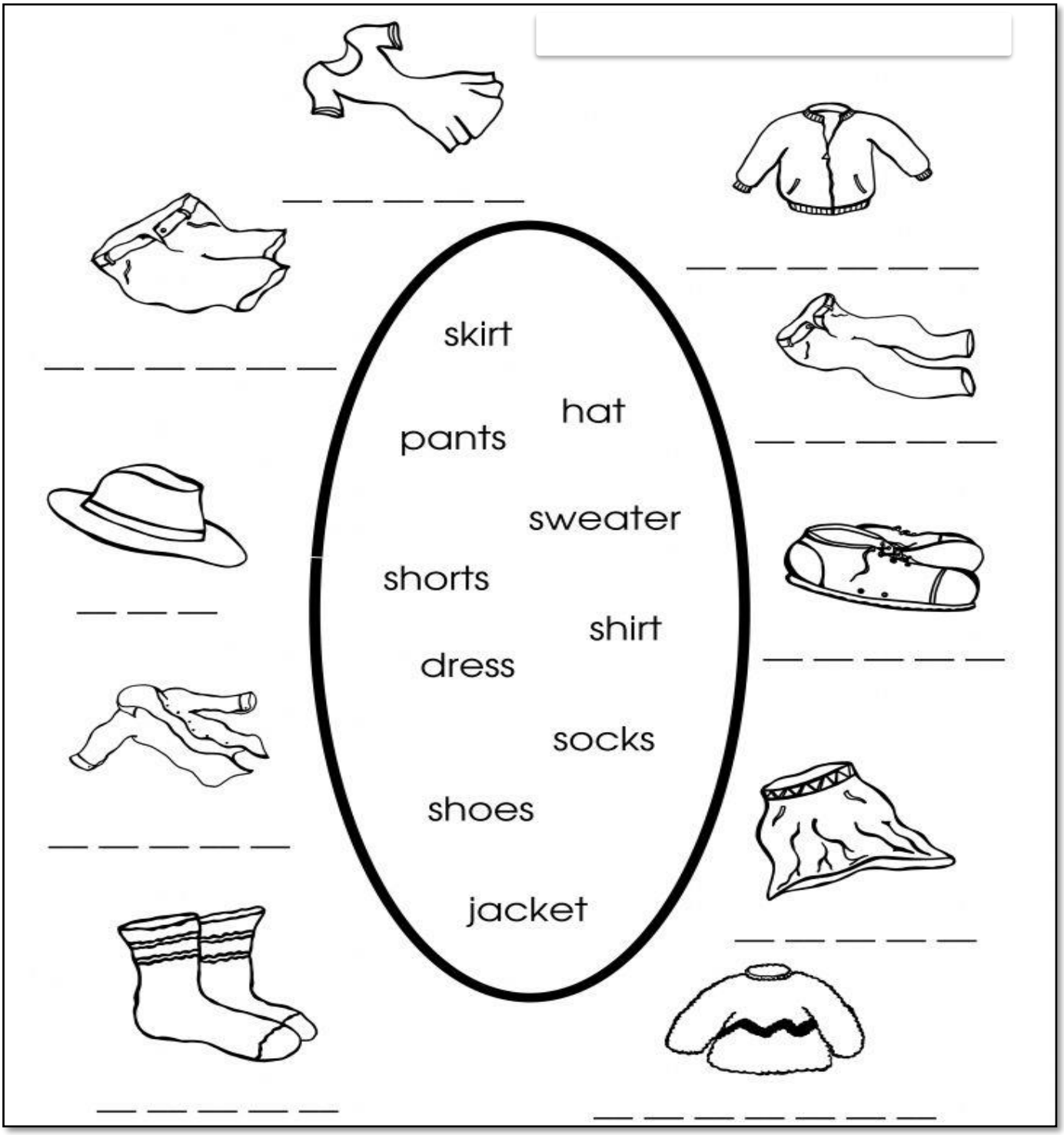

Fill in the blanks with the help of picture clues given and colour the pictures.

DELHI PUBLIC SCHOOL, GANDHINAGAR
ACADEMIC SESSION 2024-25
TERM I CBE -1

Name: _____ Roll No. _____ Date: _____

Q.I Choose the correct option for the following.

1. Rahul won a running race because he ran fastest with the help of his _____.
   i) hands ii) legs iii) mouth

2. The raw mangoes are sour in taste. Which sense organ helps us to taste?
   i) tongue ii) eyes iii) nose

3. We should always keep our nails _____.
   i) long ii) dirty iii) short

4. We wear a _____ when we go to school every day.
   i) uniform ii) costume iii) raincoat

5. We get vegetables and fruits from _____.
   i) animals ii) plants iii) sky

6. The first meal of the day is called _____.
   i) breakfast ii) lunch iii) dinner

Q. II Name the following.

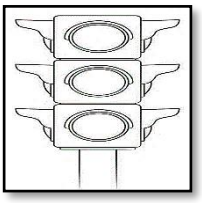

1. Three coloured light on road to control traffic.

Ans. _____

2. What do you call your father's father?

Ans. _____

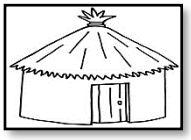

3. A house made of mud, straw and wood.

Ans. _____

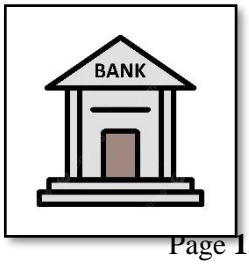

4. A neighbourhood that keeps our money and jewellery safe.

Ans. _____

DELHI PUBLIC SCHOOL, GANDHINAGAR
ACADEMIC SESSION 2024-25
TERM I REFLECTION -1

Name: _____ Roll No. _____ Date: _____

Q. I Fill in the blanks.

1. We all are _____(different /same) from each other.
2. We use our hands and legs to _____. (speak/crawl)
3. We should drink _____ (clean /dirty) water.
4. We wear _____ (simple/special) clothes for occasions.
5. We get _____ (eggs/fruit) from hen.

Q. II Draw, name and colour the following

1. One winter wear.

2. Your favourite fruit.

_____ _____

Delhi Public School, Gandhinagar
Model Questions Paper Periodic Test -I (2024-25)

Class: I	EVS	Date:
Time: 1 hour		

Name: _____ Sec: _____ Roll No.:_____

General Instructions:
(i) All the questions are compulsory.
(ii) Answer the questions as per given instructions.

Q. I Tick the correct option:

1. The thing which we like to do most in our free time is called _____.
i) school ii) sleep iii) hobby

2. Which of the following activity where we use both our hands and legs?
i) read ii) swim iii) sleep

3. Ram looks healthy and smart. Which of the following activity we should do to keep ourself fit and healthy like Ram?
i) sleep more than 8 hours ii) eat junk food iii) do exercise and yoga everyday

4. Ria wants to go for shopping but it is raining outside. Choose the correct thing to protect her from rain.
i) jacket ii) umbrella and raincoat iii) gloves

5.

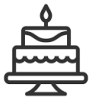

The special day when we cut the cake, and celebrate with our friends and parents is our_____.
i) report day ii) funday iii) birthday

6. Which of the following body parts is not a sense organ?
i) eyes ii) hands iii) ears

7. Choose a healthy habit which we do once a week.
i) trim our nails ii) bathing iii) brush our teeth

8. Astha's mother is a dancer. She wears _____ while performing on the stage.
i) uniform ii) party wear iii) costume

9. Which of the following pictures show the unhealthy activity?

i) 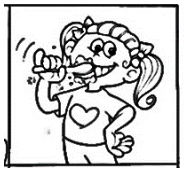

ii) 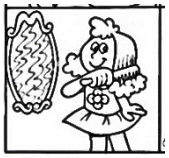

iii) 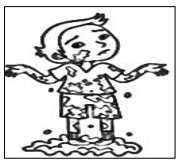

10. Ravi loves to eat mangoes. He tastes the mango with his_____.

a) 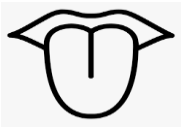

b) 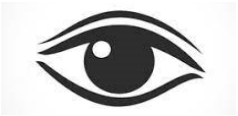

c) 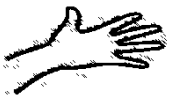

Q. II A. Fill in the blanks with the help of words given in the bracket.

i) The thing we like more than the others is our _____(favourite/different) thing.

ii) We use our_____(mouth/hands) to speak.

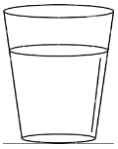

iii) Drinking _____(dirty/clean) water keeps us fit.

iv) We get _____(wool/cotton) from the fur on the body of sheep.

Q. II B. Write T for True or F for False.

i) We make fingerprints with our legs. _____

ii) Our body remains same as we grow up. _____

iii) We should wear clean and ironed clothes. _____

iv) We wear different clothes in different season. _____

Q. III Give two examples.

1. Clothes we wear in winter season.

i) _____ ii) _____

2. Activities which you like to do in free time.

i) _____ ii) _____

Q. IV Give one word for the following.

1. Name the clothes which we wear in summer season.

Ans. _____

2. Which sense organ helps us to know the colour of an object?

Ans. _____

Q. V Draw, name and colour the following.

a) The clothes we wear in rainy season

_____

b) A body part helps us to walk

_____

Delhi Public School, Gandhinagar
Model Questions Paper Half Yearly Examination (2024-25)

Class: I	EVS	Date:
Time: 2hours		M. Marks:

Name: _____ Sec: _____ Roll No:_____

General Instructions:

- **This Question Paper has 2 sections.**
- **Section A has 20 questions carrying 1 mark each.**
- **All the questions are compulsory.**
- **Answer the questions as per given instructions.**

SECTION A

Q.I Choose and tick the correct option:

1. Radhika lives in seventh floor and her house is made up of bricks, cement, iron etc. Find out the type of pukka house in which she lives.

i) hut ii) multistoried building iii) houseboat

2. The meal we eat before the dinner as snacks is called _____.

i) pre dinner ii) supper iii) nasta

3. The path where we should walk at the side of the road is called _____.

i) pavement ii) bus iii) middle of road

4. Sameer lives with his parents, grandparents, uncle, aunt, and cousins in a same house together. Sameer lives in a _____.

i) small family ii) joint family iii) big family

5. Siya wants to buy mangoes, help her from which of the following places she should go to buy the mangoes.

i) swimming pool ii) park iii) market

6. Arnav needs an envelope and post cards to write a letter to his cousin, he will get it from _____ .

i) school ii) post office iii) bus stop

7. Monika loves to eat noodles, pasta, burger. She falls sick due to eating _____ food.

i) cooked ii) junk iii) lunch Box

8. Soniya wants to cross the road, she must _____

i) run on the road

ii) look first right then left and again to the right before crossing the road.

iii) shout on the road

9. Prisha forgot to bring her compass box, now her friend Jiya gave her pencil to write. She should say _____.

i) good bye ii) sorry iii) thank you

10.

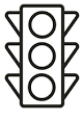

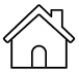

You should stop your car when the traffic light turns to _____.

i) yellow ii) red iii) green

11. Jiyan's mother keeps extra things in the _____.

i) dining room ii) drawing room iii) store room

12. Uncle, aunt, cousins are the members of same family, they are _____.

i) friends ii) relatives iii) grandparents

13. On Arnav's birthday his parents decided to go to _____ for pray in his neighbourhood.

i) temple ii) jewellery shop iii) grocery shop

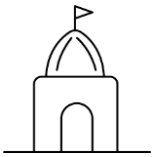

14. To avoid any accident, we should not lean over a _____.

i) doll ii) ball iii) balcony

15. In the desert, people get milk from _____.

i) cat ii) donkey iii) camel

16. Vatsal has many rooms in his house but his family eat meals in the _____

i) bed room ii) dining room iii) terrace

17. At the playground, we should not stand in front of the _____.

i) swings ii) plants iii) friends

18. We should inform our elder if anyone gets _____

i) flower ii) lollipop iii) hurt

19. We should keep our surroundings _____.

i) dirty ii) clean iii) messy

20. Which of the following options is the milk product.

i) pizza ii) fish iii) butter

SECTION B

Q.II Circle the correct option to make the sentence correct:

i) We should always **push / wait** for our turn.

ii) **Parents / Neighbours** look after the needs of a family.

iii) We go to **restaurant/ hospital** for treatment.

iv) We rest and sleep in the **storeroom / bedroom**.

v) We have **same / different** surname in our family.

vi) We have our **lunch / breakfast** in the afternoon.

Q.III Fill in the blanks:

late, house, sharp, shelter, driver, flat

i) Mother and father work together to run the _____.

ii) A house gives us _____

iii) Houses in hot places have _____roof.

iv) We should not play with _____ things.

v) We should not disturb the _____ in the moving bus.

vi) Brunch is a meal which we eat _____ in the morning.

Q.IV Write True (T) or False (F) for the given statement:

i) We should get into a moving bus. _____

ii) Mother's father is called uncle. _____

iii) We feel comfortable in our house. _____

iv) We should say sorry to other if we have done anything wrong. _____

Q.V Give two examples:

i. Special days that we celebrate with our family.

Ans. a. _____ **b.** _____

ii. Family members.

Ans. a. _____ **b.** _____

iii. Neighbourhood places.

Ans. a. _____ **b.** _____

Q.VI Answer the following questions:

i. Why do we need food?

Ans. We need food to _____ stay _____ and to get energy to work and play.

ii. What does a good house have?

Ans. A good house has many _____ and windows, lots of plants and _____ to throw waste.

iii. What is a family?

Ans. A family is a group of _____ who are related to each other and _____ together.

Q.VII

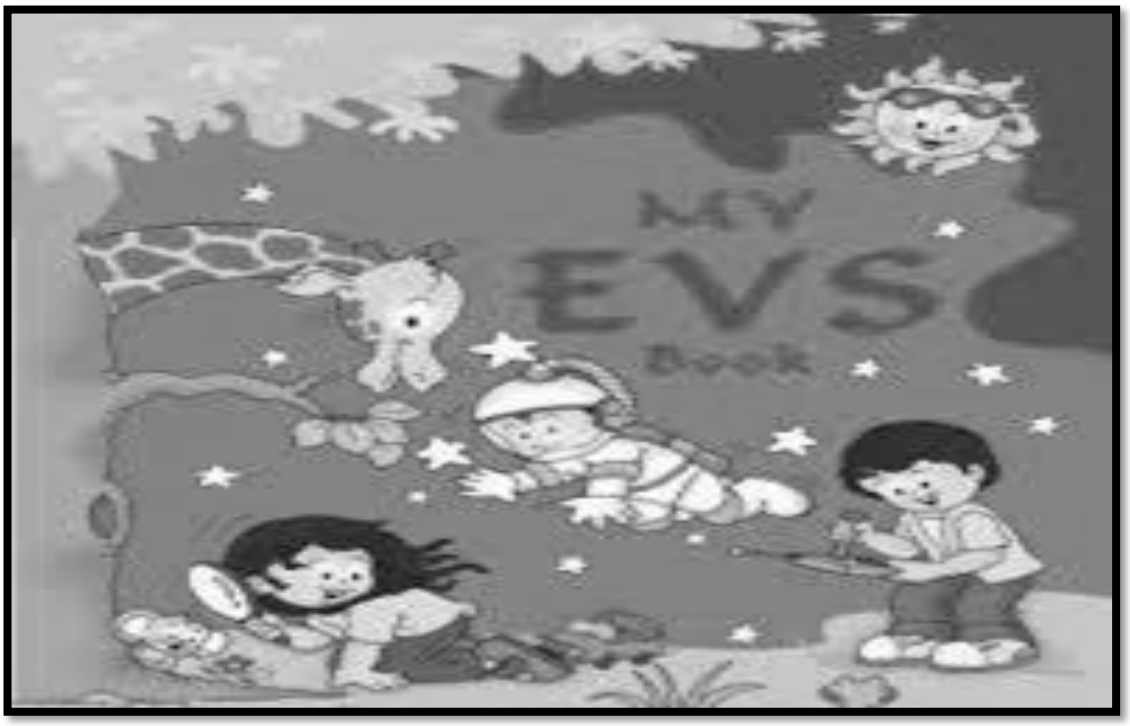

Draw, name and colour:

1. A pukka house

2. A food from animal

EVS

Student's Buddy

Class - I

Term - II

(Session -2024-25)

Subject: EVS

DELHI PUBLIC SCHOOL, GANDHINAGAR
ACADEMIC SESSION 2024-25
WORKSHEET – 10

Ch-10 My School

Name: _____ Roll No. _____ Date: _____

Q.I There are many things we learn in the school. Write the name of some of the activities as per the pictures given below:

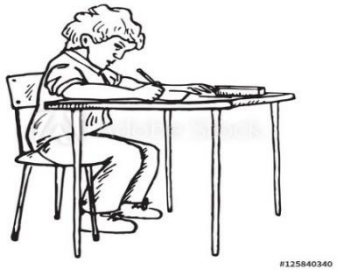	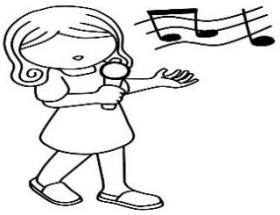	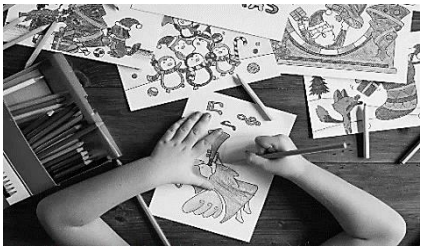
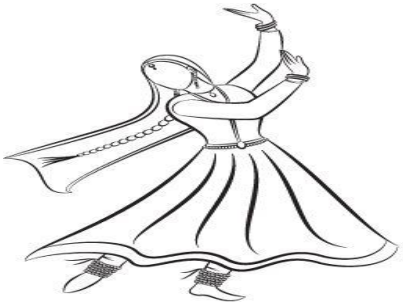	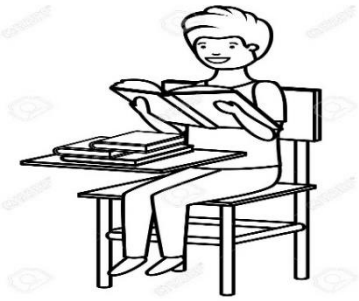	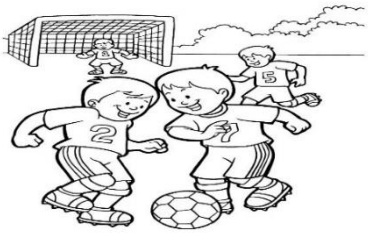
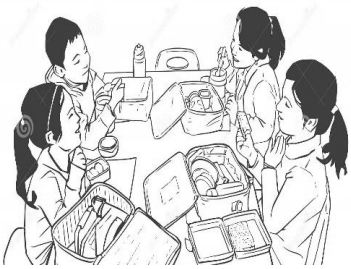	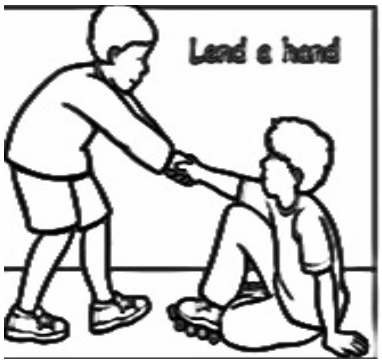	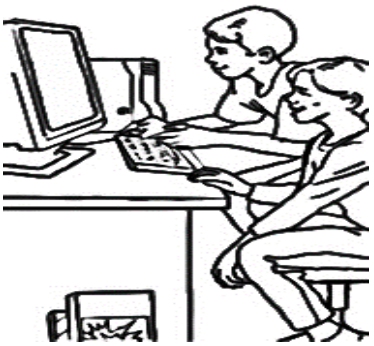

DELHI PUBLIC SCHOOL, GANDHINAGAR
ACADEMIC SESSION 2024-25
WORKSHEET – 11

Ch-11 People Who Help Us

Name: _____ Roll No. _____ Date: _____

Q.I

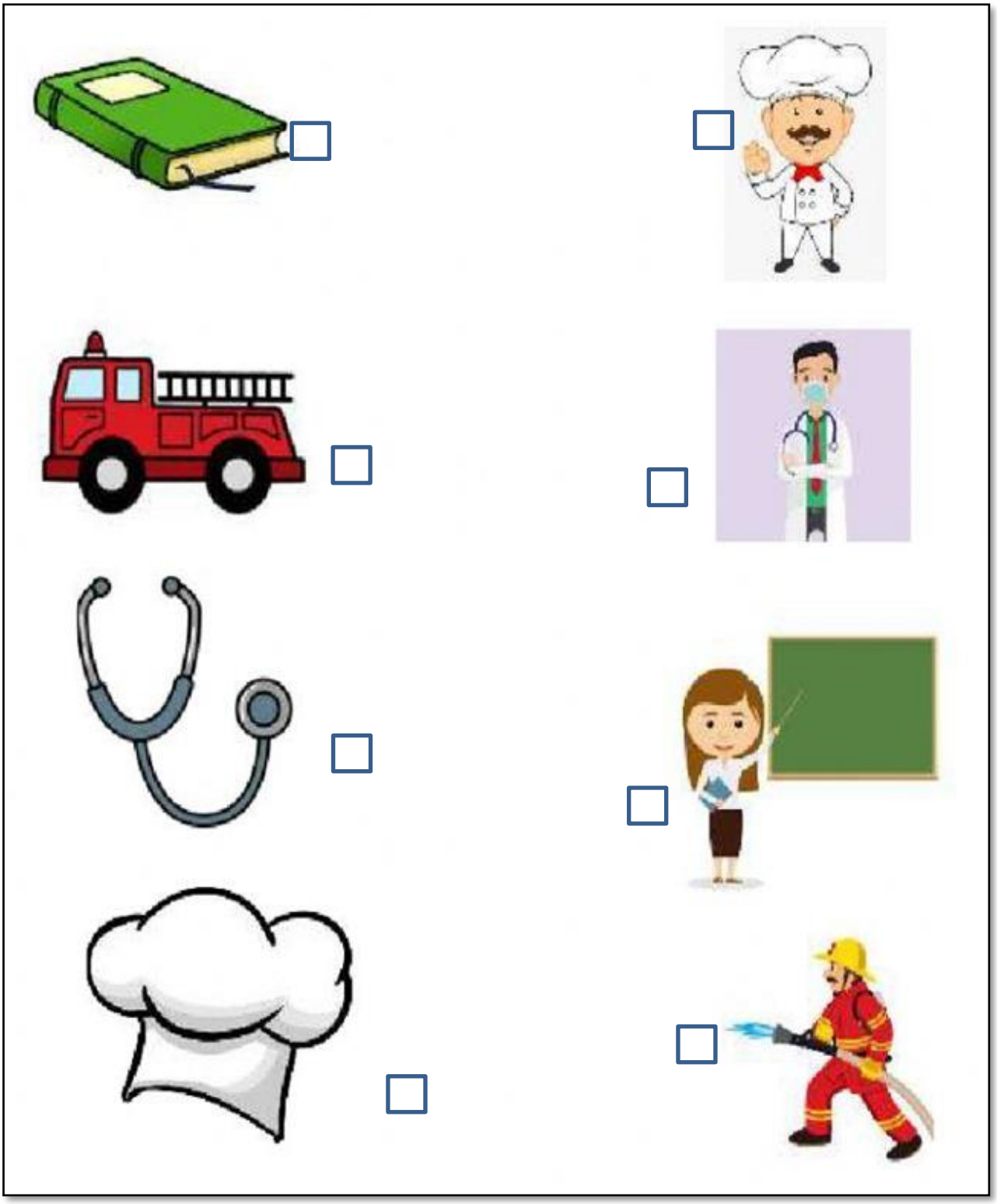

Match the following.

DELHI PUBLIC SCHOOL, GANDHINAGAR
ACADEMIC SESSION 2024-25
WORKSHEET – 12

Ch-12 Festivals We Celebrate

Name: _____ Roll No. _____ Date: _____

Q.I Identify the given pictures of religious festivals and write their names.

Republic Day	Gandhi Jayanti	Independence Day

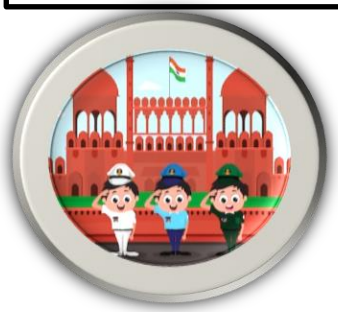

_____

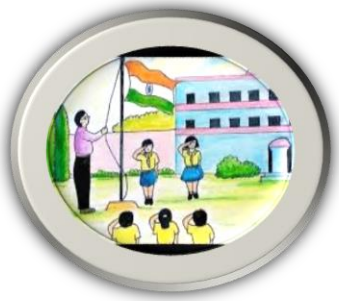

_____

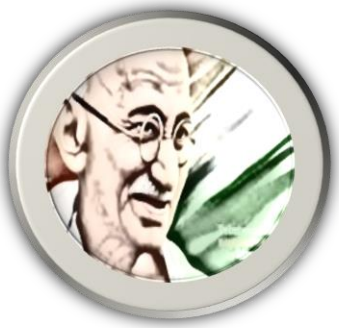

_____

Q.II

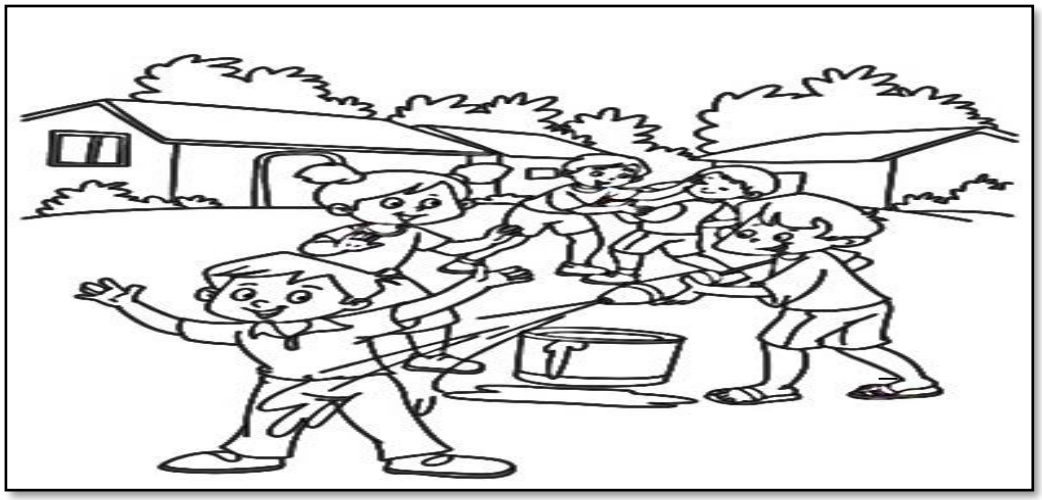

Identify the festival and colour the picture –

_____

DELHI PUBLIC SCHOOL, GANDHINAGAR
ACADEMIC SESSION 2024-25
WORKSHEET – 13

Ch-13 Travelling is Fun

Name: _____ Roll No. _____ Date: _____

Q.I

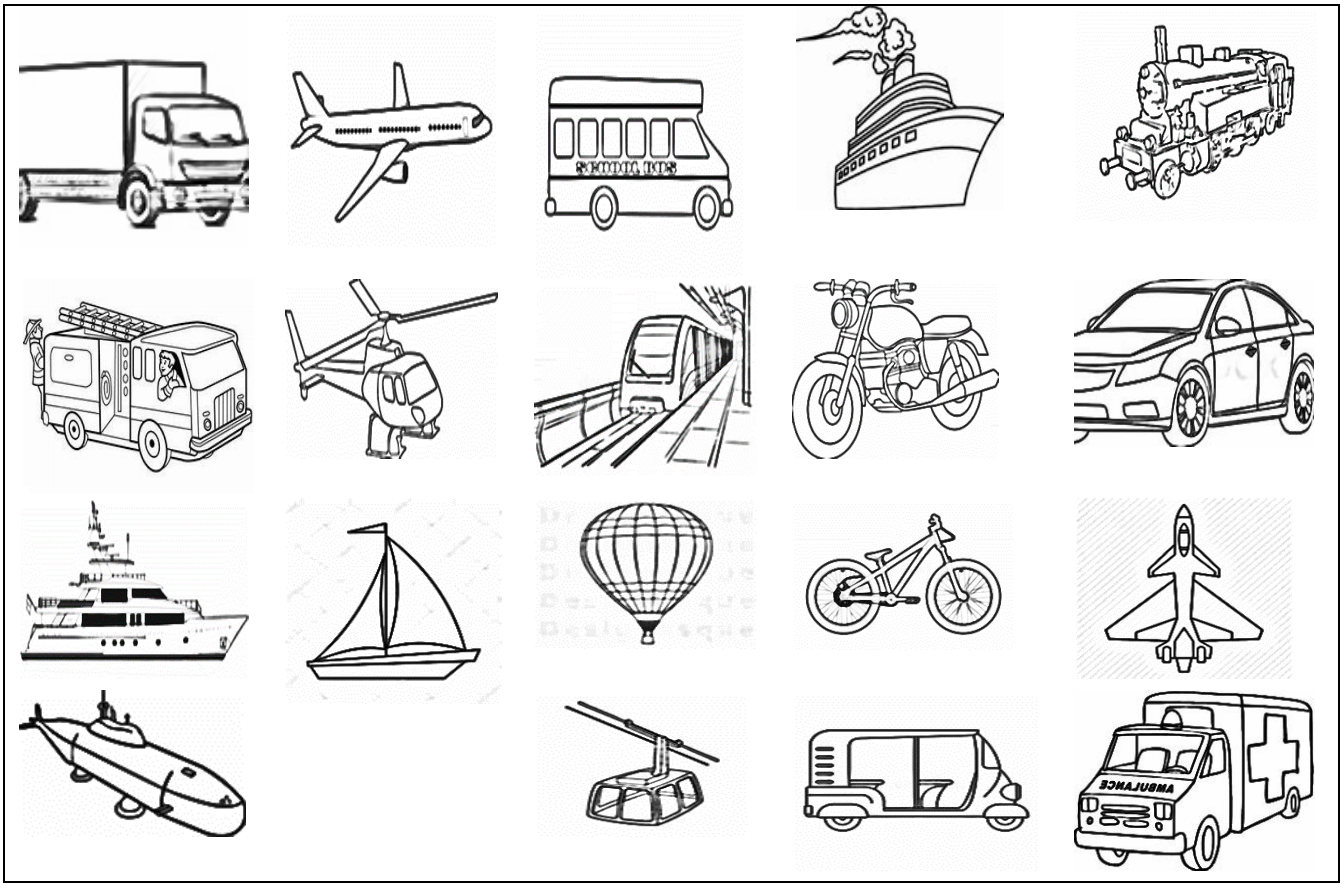

Given below are the pictures of some means of transport. Colour the land transport with RED, Air transport with BLUE, Rail transport with YELLOW and the water transport with GREEN.

Name the fastest means of transport. _____

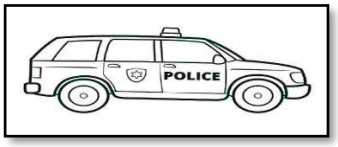

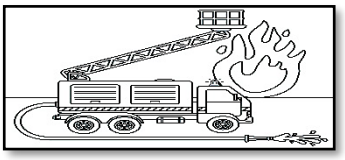

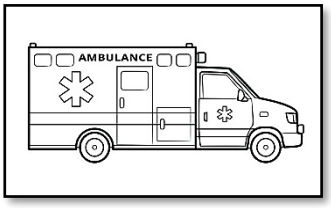

Write the special numbers which we can use in case of emergency.

Police _____

Fire _____

Ambulance _____

DELHI PUBLIC SCHOOL, GANDHINAGAR
ACADEMIC SESSION 2024-25
WORKSHEET – 14

Ch-14 The World of Plants

Name: _____ Roll No. _____ Date: _____

Q.I

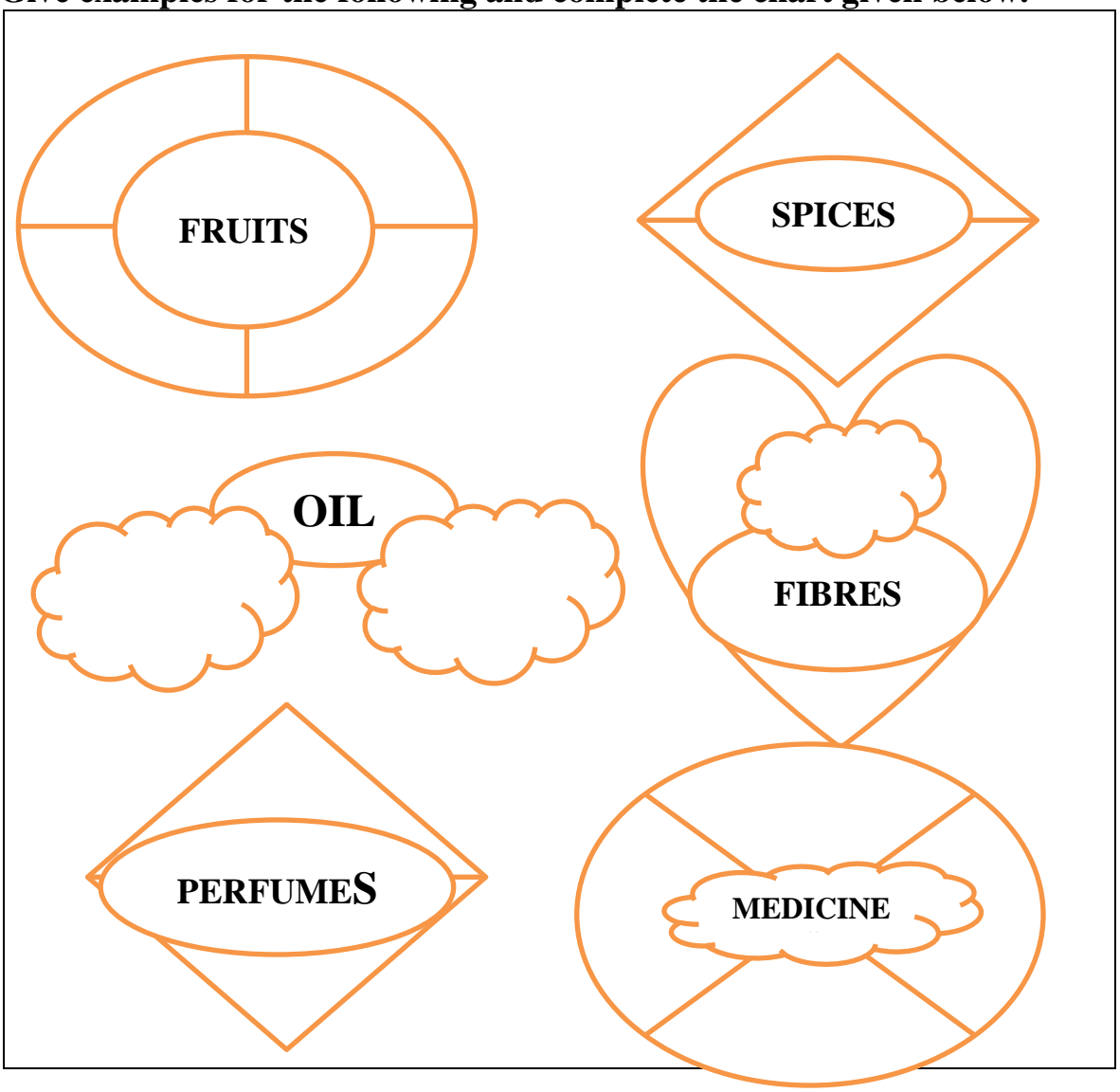

Give examples for the following and complete the chart given below.

Q. II Draw, name and colour parts of plants.

DELHI PUBLIC SCHOOL, GANDHINAGAR
ACADEMIC SESSION 2024-25
WORKSHEET – 15

Ch-15 The World of Animals

Name: _____ Roll No. _____ Date: _____

Q.I Draw, name and colour any two things which we get from these animals-

COW	HEN	SHEEP

Q.II

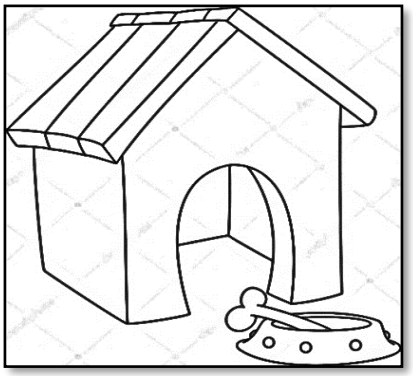

Write the name of the animals and their houses as per the images given below. Also, colour the same.

Name of the animal _____

Name of the house _____

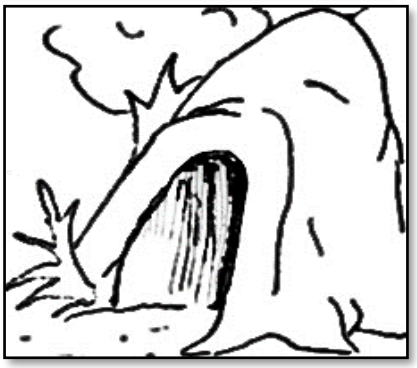

Name of the animal_____

Name of the house _____

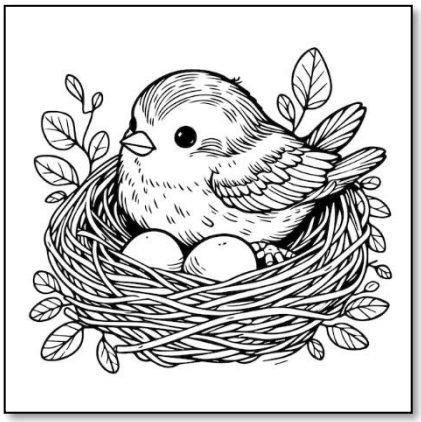

Name of the animal_____

Name of the house _____

DELHI PUBLIC SCHOOL, GANDHINAGAR
ACADEMIC SESSION 2024-25
WORKSHEET – 16

Ch-16 Water and Air

Name: _____ Roll No. _____ Date: _____

Q.I

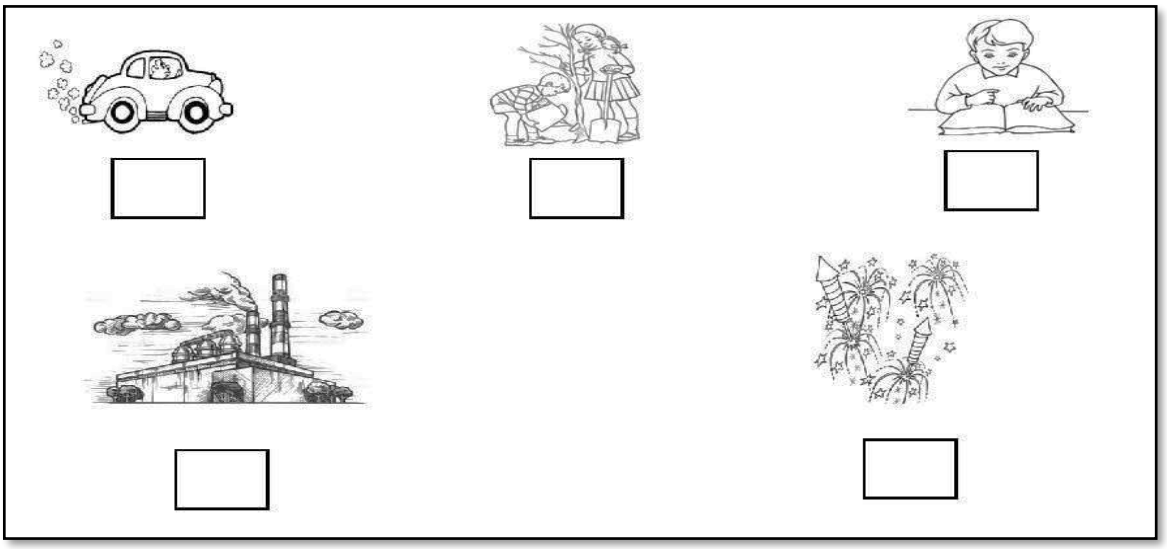

Put a tick on what pollutes the Air.

Q.II Identify and name the different sources of water.

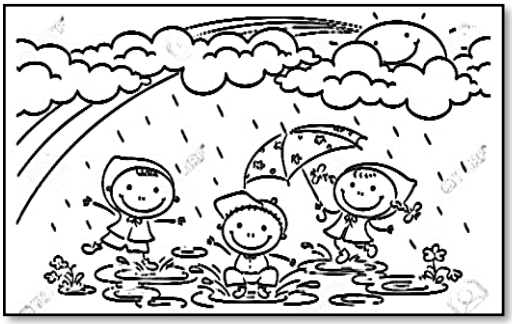

_____

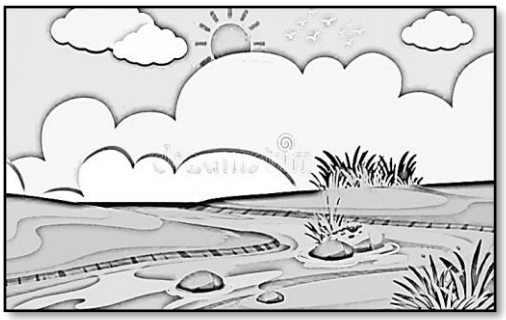

_____

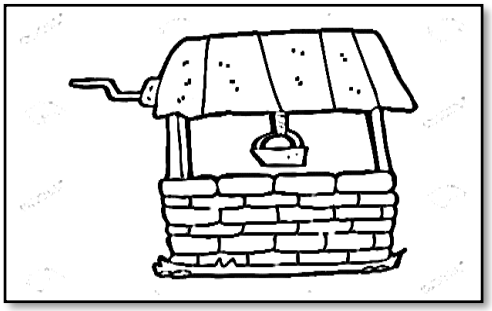

_____

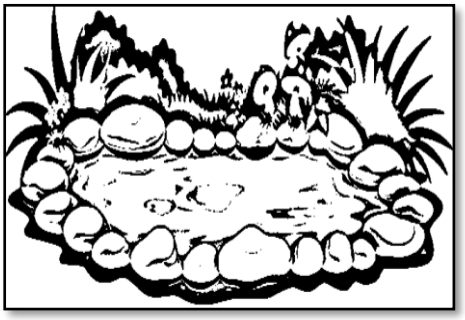

_____

DELHI PUBLIC SCHOOL, GANDHINAGAR
ACADEMIC SESSION 2024-25
WORKSHEET – 17

Ch-17 Weather
Ch-18 In The Sky

Name: _____ Roll No. _____ Date: _____

Q.I

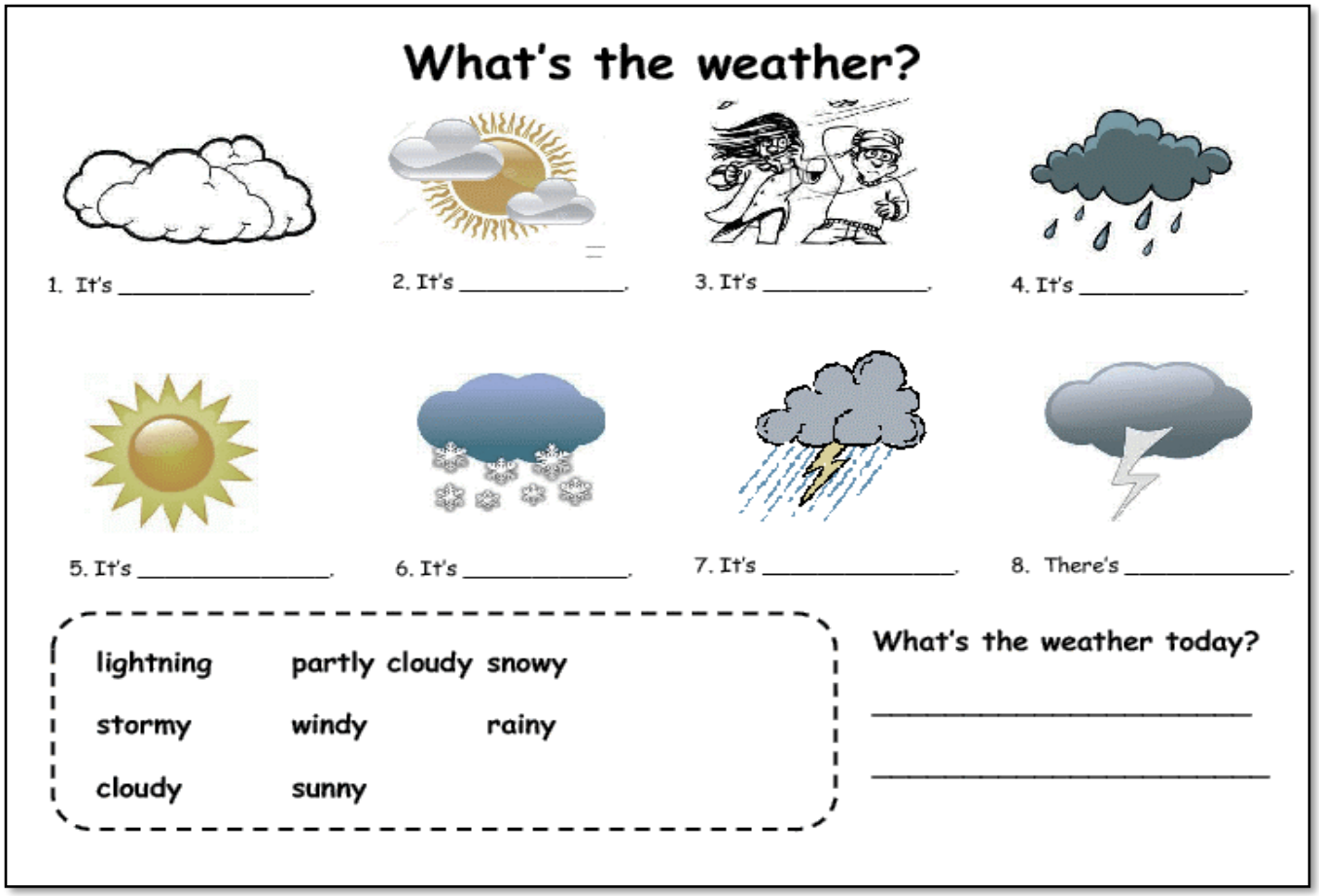

Look at the picture clues and with the help of help box fill in the blanks.

Q.II

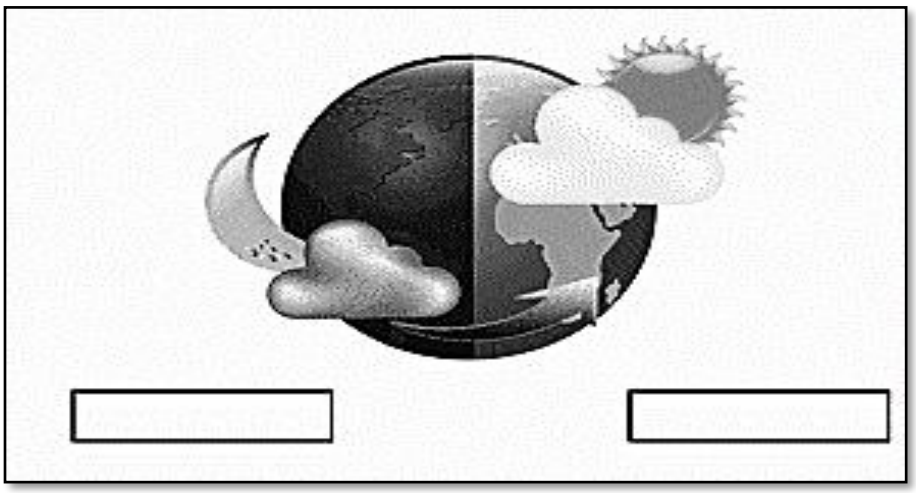

Write Day and Night correctly in given boxes

DELHI PUBLIC SCHOOL, GANDHINAGAR
ACADEMIC SESSION 2024-25
TERM II SEA -2 WORKSHEET

Name: _____ Roll No. _____ Date: _____

Q.I

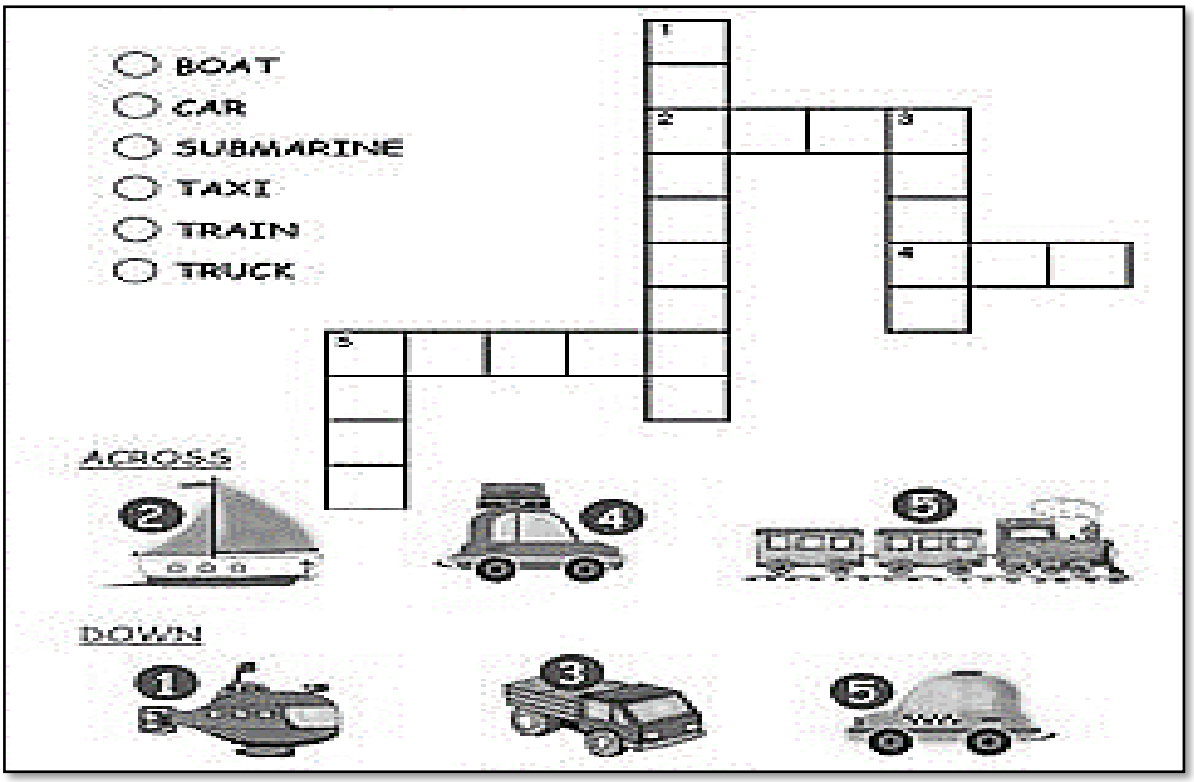

Complete the word puzzle.

Q. II

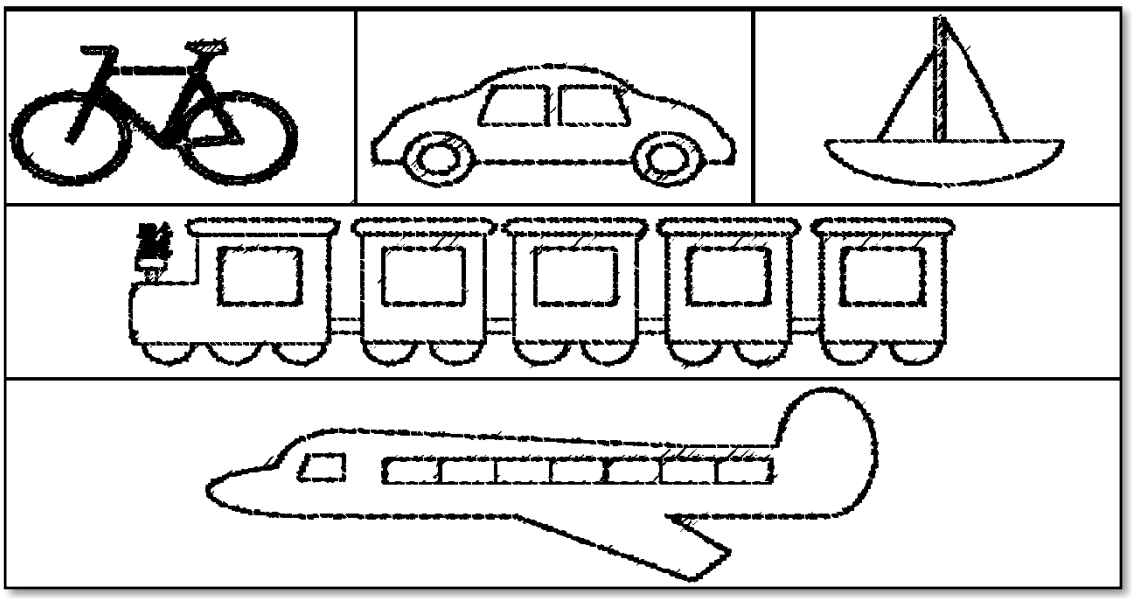

Trace the pictures and colour.

DELHI PUBLIC SCHOOL, GANDHINAGAR
ACADEMIC SESSION 2024-25
TERM II AIL -2 WORKSHEET

Name: _____ **Roll No.** _____ **Date:** _____

Q.I

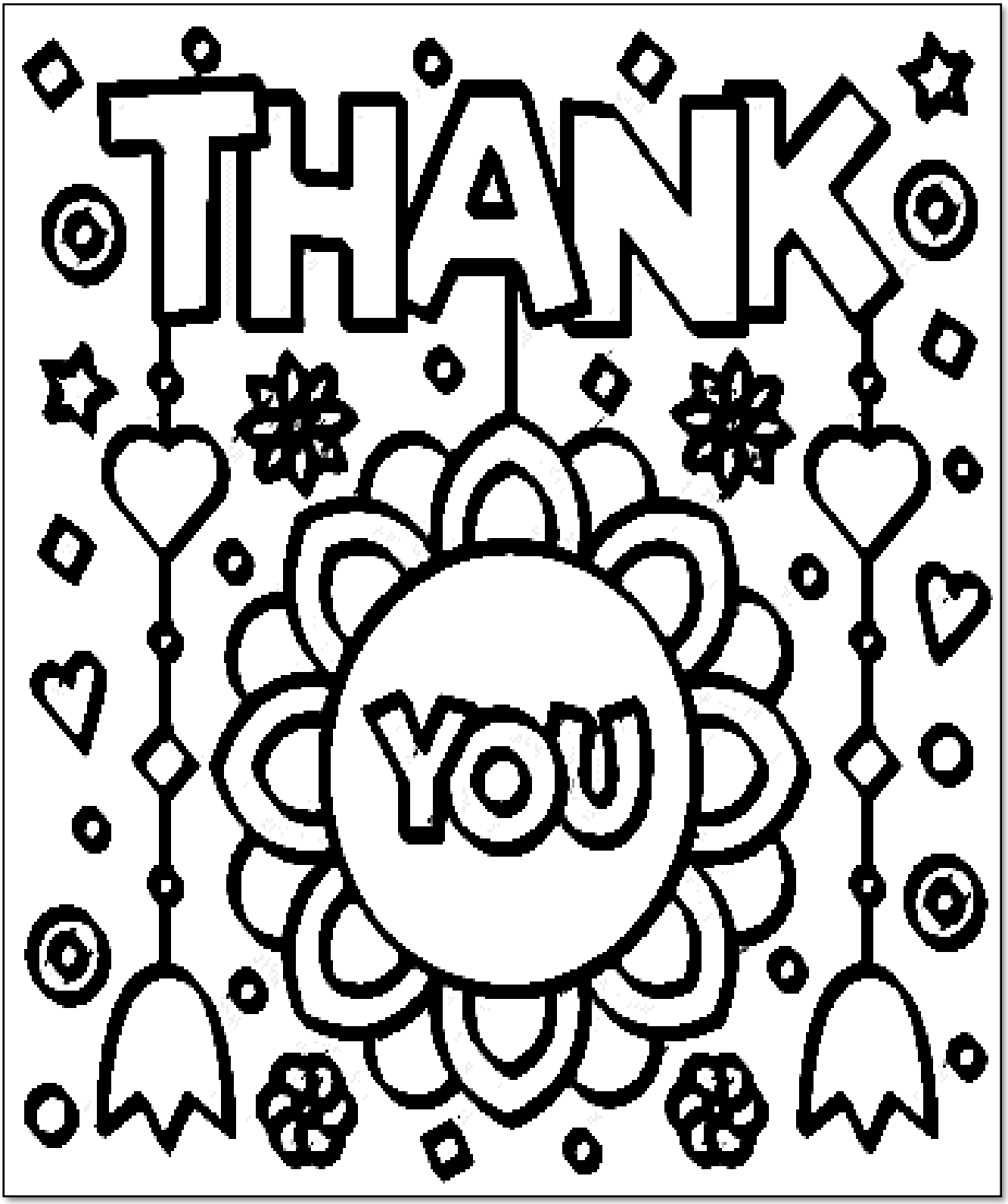

Colour and decorate the below given Thank you Card for the people who help us.

DELHI PUBLIC SCHOOL, GANDHINAGAR
ACADEMIC SESSION 2024-25
TERM II CBE -2 WORKSHEET

Name: _____ Roll No. _____ Date: _____

Q.I Choose the correct option for the following.

1. **Plants that creeps on ground are called_____**
   i) creepers ii) trees iii) herbs

2. **Cows are _____ animals**
   i) wild ii) domestic iii) water

3. **Festival of lights**
   i) Diwali ii) Holi iii) Bihu

4. **It is a room which has many books to read silently in our school.**
   i) canteen ii) library iii) computer room

5. **Raj was walking and suddenly someone snatched his bag, who will help Raj to get his bag back?**
   i) postman ii) policeman iii) doctor

Q. II

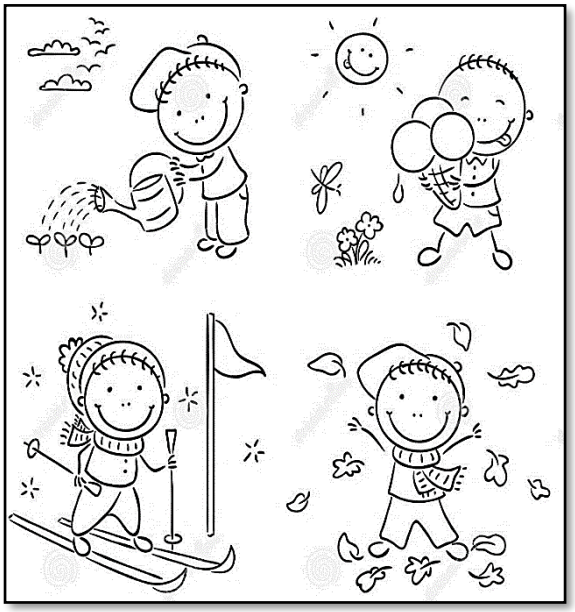

In below given picture, identify the different seasons and write the same in below given box. Also, write any two things which we used in these seasons-

Seasons	Things we use	

DELHI PUBLIC SCHOOL, GANDHINAGAR
ACADEMIC SESSION 2024-25
TERM II REFLECTION -2 WORKSHEET

Name: _____ Roll No. _____ Date: _____

Q. I Fill in the blanks.

1. We can make _____ (cheese/egg) from milk.

2. Animals that live in forest are called_____(wild/domestic) animals.

3. We should not _____ (push/ sleep) each other while boarding the school bus.

4. Aeroplane is the _____(slowest/fastest) means of transport.

5. We get fruits and vegetables from _____. (plants/animals)

Q. II Draw, name and colour the following

Any two root vegetables	
Herb	**Shrub**
Any one water transport	

Delhi Public School, Gandhinagar
Model Questions Paper Periodic Test – II (2024-25)

Class: I	EVS	Date:
Time: 1 hour		M. Marks:

Name: _____ **Sec:** _____ **Roll No.:**_____

General Instructions:
(i) All the questions are compulsory.
(ii) Answer the questions as per given instructions.

Q.I Tick the correct option:

1. Where do we go to learn, read, and write?

i) 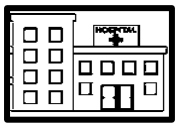

ii) 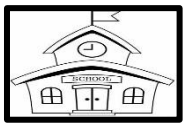

iii) 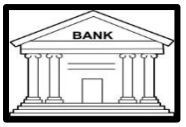

2. Ship, steamer, boat and motor boat are the means of _____ transport.

i) air ii) land iii) water

3. Rohan went to the market to buy fruits and vegetables. He saw a _____selling fruits and vegetables in the market.

i) greengrocer ii) tailor iii) mason

4. Rita's washroom tap is leaking. She wants a _____to fix it.

i) plumber ii) barber iii) cleaner

5. Gurpurab is celebrated to mark the birthday of _____.

i) Shri Krishna ii) Jesus Christ iii) Guru Nanak Dev

6. We should not burst crackers on Diwali because it is _____.

i) scary ii) harmful for the environment iii) none of these

7. The clothes we wear in school are called _____.

i) apron ii) uniforms iii) kurta

8. The room where we keep many books for reading?

i) library ii) playground iii) staffroom

9. Sarita's shoe broke while playing cricket. She went to a _____ to get a broken shoe mend.

i) gardener ii) cobbler iii) plumber

10. Which of the following has three wheels and an engine?

i) car ii) tonga iii) auto rickshaw

Q.II Fill in the blanks:

i. A parade is held at Kartavya Path on _____ every year.
(Gandhi Jayanti / Republic Day)

ii. A _____ uses cement, bricks and concrete to build a house. (**doctor /mason)**

iii. An aeroplane, helicopter, and hot air balloon are means of _____ transport.(**air / water**)

iv.A _____ takes care of the plants in the garden. (**cleaner /gardener**)

Q.III Write T for True or F for False:

1. Holi is the festival of lights. _____
2. A cook makes furniture for us. _____
3. People pray in a church on Christmas. _____
4. Children learn many things in school. _____

Q.IV Give two examples:

1.Vehicles pulled by animals.

Ans. a._____ b. _____

2. Rooms in a school

Ans. a._____ b. _____

Q.V Answer in one word of the following:

1. It is the fastest means of transport.

Ans._____

2. A person who catches thieves and gives us protection.

Ans._____

3. Name the place where teachers sit and do their work in their free periods.

Ans._____.

4. Who hoists the national flag on Independence Day?

Ans. _____ .

Q.VI Draw, name and colour the following:

1. Water transport

_____

2. A decorative item use in Diwali

_____

Delhi Public School, Gandhinagar
Model Questions Paper Annual Examination (2024-25)

Class: I	EVS	Date:
Time: 1 hour		M. Marks:

Name: _____ Sec: _____ Roll No.:_____

General Instructions:
i)*This Question Paper has 2 sections.*
ii) *Section A has 20 questions carrying 1 mark each.*
iii)*All the questions are compulsory.*
iv)*Answer the questions as per given instructions.*

Section-A

Q.I Tick the correct option:

1.**Which of these food items do we get from plants?**
i) eggs ii) vegetables iii) milk

2. Which of the following animals is a domestic animal?
i) 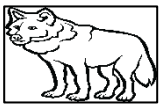 ii) 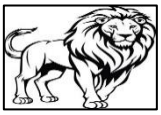 iii) 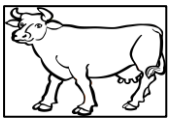

3. Pumpkin plant 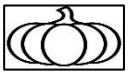 **is an example of a _____ .**
i) creeper ii) climber iii) tree

4. Air helps birds to _____.
i) walk ii) sleep iii) fly

5. We get wool from _____
i) jute plant ii) sheep iii) silkworm

6. Air help us to _____
i) breathe ii) stomach iii) brain

7. Knife is an object which should be used by _____.
i) chidren ii) adults iii) both i and ii

8. The biggest water body is _____.
i) river ii) lake iii) ocean

9.On a rainy day the weather becomes _____
i) cold ii) sunny iii) windy

10. Your father's father is your _____.

i) grandfather ii) grandmother iii) father

11. Arun is very thirsty. Which of the following source of water will he use to drink in his house?

i) ocean ii) sea iii) tap water

12. Where do you find Sun, Moon, stars?

i) night ii) cloud iii) sky

13. The _____ keeps changing every day.

i) season ii) climate iii) weather

14. Ravi is selected for school annual function, and he will be act as an Army man. Now he needs to wear a _____

i) uniform ii) woollen clothes iii) raincoat

15. Nia and her family plan to go to a hill station. They should buy _____ clothes for themselves.

i) cotton ii) swimming suit iii) woollen

16. Mahek falls ill very frequently. She should eat_____ food.

i) healthy ii) junk iii) unhealthy

17. Which of the following is an insect?

i) butterfly ii) sparrow iii) pigeon

18.We get vegetables. fruit, pulses from _____.

i) animals ii) plants iii) air

19. Which of the following is not a property of clean water?

i) has smell ii) colourless iii) tasteless

20. _____ help us to cover our bodies.

i) petals 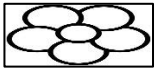 ii) clothes 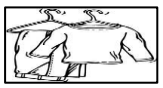 iii) leaves 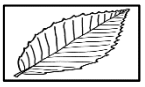

Q.II Fill in the blanks with the help of the words given in the bracket:

1. Branches of the trees move on a _____ day. **(sunny / windy)**

2. The _____ gives us light and warmth. **(water / sun)**

3. _____ part of the plant grows below the ground. **(Root / Stem)**

4. A _____ lives on land as well as in water. **(frog / cow)**

5. All living being need air to _____ **(grow / breathe)**

Q.III Write T for the true statement and F for the false statement:

1. The shape of the Moon does not change every night. ( )

2. When snow falls, it becomes very cold. ( )

3. We get water from trees. ( )

4. Air is made up of many gases. ( )

Q.IV Give two examples:

1, Animals that live on trees

Ans. _____ , _____

2. herbs

Ans. _____ , _____

3. birds

Ans. _____ , _____

Q.V Name the following:

Sun, creepers , zebra crossing , domestic

1. We should always cross the road from _____

Ans._____

2. Animal that we keep on farm and that are useful to us.

Ans._____

3. The plants that grow along the ground

Ans._____

4. The brightest object in the sky during daytime

Ans. _____

Q.VI Answer the following questions:

i) How does the weather become after rain?

Ans: _____.

ii) Why is water important for us?

Ans: _____.

Q.VII Draw, name and colour :

i) a water animal

ii Any one food from plant

_____

_____